Topic Check In - 6.05 Language of functions

1. Use the function machine to find the value of y when $x = 4$.

$x \longrightarrow \boxed{\times 2} \longrightarrow \boxed{+3} \longrightarrow y$

2. Use the function machine to find the value of y when $x = {}^{-}3$.

$x \longrightarrow \boxed{\times 4} \longrightarrow \boxed{-5} \longrightarrow y$

3. Complete the empty box in the function machine below.

$5 \longrightarrow \boxed{} \longrightarrow \boxed{+3} \longrightarrow 63$

4. Find a formula for y in terms of x for this function machine.

$x \longrightarrow \boxed{\times 5} \longrightarrow \boxed{-3} \longrightarrow y$

5. Complete the boxes to make the formula $y = 3(x - 1)$.

$x \longrightarrow \boxed{} \longrightarrow \boxed{} \longrightarrow y$

6. Explain why the value of y is always the same as the value of x for this function machine.

$x \longrightarrow \boxed{\sqrt{}} \longrightarrow \boxed{\text{Square}} \longrightarrow y$

7. Jane says that if you double the value of x you double the value of y when using this function machine. Show that Jane is wrong.

$x \longrightarrow \boxed{\times 4} \longrightarrow \boxed{-1} \longrightarrow y$

8. Explain why for any value of x both function machines give the same value of y.

$x \longrightarrow \boxed{+2} \longrightarrow \boxed{\times 3} \longrightarrow y$

$x \longrightarrow \boxed{\times 3} \longrightarrow \boxed{+6} \longrightarrow y$

9. An approximate rule for changing from degrees Celsius *(C)* to degrees Fahrenheit *(F)* is:

   Double *C* and add 30.

   Draw a function machine to convert degrees Fahrenheit *(F)* to degrees Celsius *(C)*.

10. Tom has the choice of renting a car from either the Cosy Car Company or the Dozy Car Company. The function machines below show how total cost *(C)* is calculated based upon the number of rental days *(D)*. Use the information to explain when it would be better to rent a car from the Cosy Car Company.

Cosy Cars

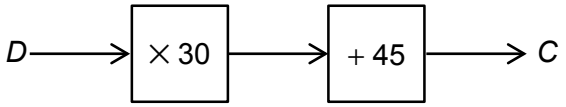

Dozy Cars

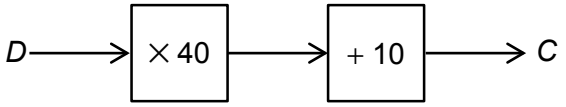

Extension

When the numbers 2, 3, 4, 5 are inputs, the outputs are 3, 9, 15, 21.

a)

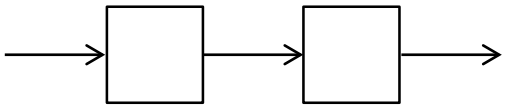

Create a 2-step function machine for these inputs and outputs.

b)

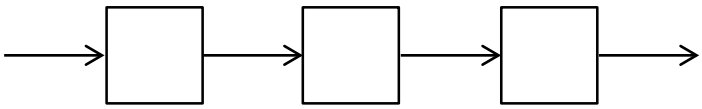

Create a 3-step function machine for these inputs and outputs.

Answers

1. 11

2. -17

3. $\times 12$

4. $y = 5x - 3$

5. $x \longrightarrow \boxed{-1} \longrightarrow \boxed{\times 3} \longrightarrow y$

6. $\sqrt{\ }$ and square are inverse (accept opposite) operations.

7. Choose an appropriate x value and its double. Show that these two inputs do not result in outputs that are different by a multiple of 2.
   e.g. $x = 3$ gives $y = 11$, but $x = 6$ gives $y = 23$.
   $2 \times 11 = 22$ not 23.

8. First formula is $y = 3(x+2) = 3x + 6$.
   Second formula is $y = 3x + 6$.

9. $F \longrightarrow \boxed{-30} \longrightarrow \boxed{\div 2} \longrightarrow C$

10. Results table or equivalent method.

Days	1	2	3	4	5	6
Cosy	75	105	135	165	195	225
Dozy	50	90	130	170	210	250

Tom should rent his car from the Cosy Car Company if he wants a car for four or more days.

Extension

a) $x \longrightarrow \boxed{\times 6} \longrightarrow \boxed{-9} \longrightarrow y$

b) $x \longrightarrow \boxed{-2} \longrightarrow \boxed{\times 6} \longrightarrow \boxed{+3} \longrightarrow y$

$x \longrightarrow \boxed{-1} \longrightarrow \boxed{\times 6} \longrightarrow \boxed{-3} \longrightarrow y$

We'd like to know your view on the resources we produce. By clicking on the 'Like' or 'Dislike' button you can help us to ensure that our resources work for you. When the email template pops up please add additional comments if you wish and then just click 'Send'. Thank you.

OCR Resources: *the small print*

OCR's resources are provided to support the teaching of OCR specifications, but in no way constitute an endorsed teaching method that is required by the Board, and the decision to use them lies with the individual teacher. Whilst every effort is made to ensure the accuracy of the content, OCR cannot be held responsible for any errors or omissions within these resources. We update our resources on a regular basis, so please check the OCR website to ensure you have the most up to date version.

© OCR 2015 - This resource may be freely copied and distributed, as long as the OCR logo and this message remain intact and OCR is acknowledged as the originator of this work.

OCR acknowledges the use of the following content: Maths and English icons: Air0ne/Shutterstock.com

Assessment Objective	Qu.	Topic	R	A	G
AO1	1	Use a function machine with positive numbers.			
AO1	2	Use a function machine with negative numbers.			
AO1	3	Find a missing operation in a function machine.			
AO1	4	Derive a formula from a function machine.			
AO1	5	Apply a formula to a function machine.			
AO2	6	Understand inverse operations.			
AO2	7	Understand order of operations in function machines.			
AO2	8	Understand order of operations in function machines.			
AO3	9	Translate a problem in words to a function machine.			
AO3	10	Solve a problem using function machines.			

Assessment Objective	Qu.	Topic	R	A	G
AO1	1	Use a function machine with positive numbers.			
AO1	2	Use a function machine with negative numbers.			
AO1	3	Find a missing operation in a function machine.			
AO1	4	Derive a formula from a function machine.			
AO1	5	Apply a formula to a function machine.			
AO2	6	Understand inverse operations.			
AO2	7	Understand order of operations in function machines.			
AO2	8	Understand order of operations in function machines.			
AO3	9	Translate a problem in words to a function machine.			
AO3	10	Solve a problem using function machines.			

Assessment Objective	Qu.	Topic	R	A	G
AO1	1	Use a function machine with positive numbers.			
AO1	2	Use a function machine with negative numbers.			
AO1	3	Find a missing operation in a function machine.			
AO1	4	Derive a formula from a function machine.			
AO1	5	Apply a formula to a function machine.			
AO2	6	Understand inverse operations.			
AO2	7	Understand order of operations in function machines.			
AO2	8	Understand order of operations in function machines.			
AO3	9	Translate a problem in words to a function machine.			
AO3	10	Solve a problem using function machines.			

Assessment Objective	Qu.	Topic	R	A	G
AO1	1	Use a function machine with positive numbers.			
AO1	2	Use a function machine with negative numbers.			
AO1	3	Find a missing operation in a function machine.			
AO1	4	Derive a formula from a function machine.			
AO1	5	Apply a formula to a function machine.			
AO2	6	Understand inverse operations.			
AO2	7	Understand order of operations in function machines.			
AO2	8	Understand order of operations in function machines.			
AO3	9	Translate a problem in words to a function machine.			
AO3	10	Solve a problem using function machines.			