OCR
Oxford Cambridge and RSA

Friday 12 June 2015 – Morning

A2 GCE MATHEMATICS (MEI)

4753/01 Methods for Advanced Mathematics (C3)

QUESTION PAPER

Candidates answer on the Printed Answer Book.

OCR supplied materials:
- Printed Answer Book 4753/01
- MEI Examination Formulae and Tables (MF2)

Other materials required:
- Scientific or graphical calculator

Duration: 1 hour 30 minutes

3092842128

INSTRUCTIONS TO CANDIDATES

These instructions are the same on the Printed Answer Book and the Question Paper.

- The Question Paper will be found inside the Printed Answer Book.
- Write your name, centre number and candidate number in the spaces provided on the Printed Answer Book. Please write clearly and in capital letters.
- **Write your answer to each question in the space provided in the Printed Answer Book**. Additional paper may be used if necessary but you must clearly show your candidate number, centre number and question number(s).
- Use black ink. HB pencil may be used for graphs and diagrams only.
- Read each question carefully. Make sure you know what you have to do before starting your answer.
- Answer **all** the questions.
- Do **not** write in the bar codes.
- You are permitted to use a scientific or graphical calculator in this paper.
- Final answers should be given to a degree of accuracy appropriate to the context.

INFORMATION FOR CANDIDATES

This information is the same on the Printed Answer Book and the Question Paper.

- The number of marks is given in brackets **[ ]** at the end of each question or part question on the Question Paper.
- You are advised that an answer may receive **no marks** unless you show sufficient detail of the working to indicate that a correct method is being used.
- The total number of marks for this paper is **72**.
- The Printed Answer Book consists of **16** pages. The Question Paper consists of **8** pages. Any blank pages are indicated.

INSTRUCTION TO EXAMS OFFICER / INVIGILATOR

- Do not send this Question Paper for marking; it should be retained in the centre or recycled. Please contact OCR Copyright should you wish to re-use this document.

© OCR 2015 [M/102/2652]
DC (ST/CGW) 78852/7
OCR is an exempt Charity

Section A (36 marks)

1

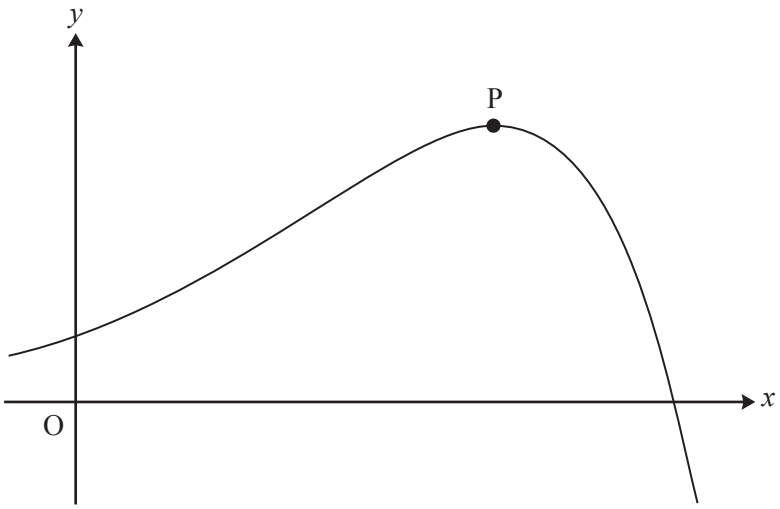

Fig. 1

Fig. 1 shows part of the curve $y = e^{2x} \cos x$.

Find the coordinates of the turning point P. **[6]**

2 Find $\int \sqrt[3]{2x-1}\,dx$. **[4]**

3 Find the exact value of $\int_1^2 x^3 \ln x\,dx$. **[5]**

4

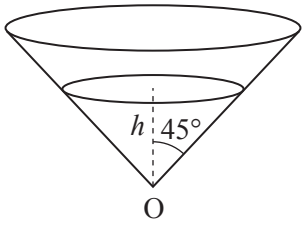

Fig. 4

Fig. 4 shows a cone with its axis vertical. The angle between the axis and the slant edge is 45°. Water is poured into the cone at a constant rate of $5\,\text{cm}^3$ per second. At time t seconds, the height of the water surface above the vertex O of the cone is h cm, and the volume of water in the cone is $V\,\text{cm}^3$.

Find V in terms of h.

Hence find the rate at which the height of water is increasing when the height is 10 cm.

[You are given that the volume V of a cone of height h and radius r is $V = \frac{1}{3}\pi r^2 h$]. **[5]**

5 A curve has implicit equation $y^2 + 2x \ln y = x^2$.

Verify that the point (1, 1) lies on the curve, and find the gradient of the curve at this point. **[6]**

6 Solve each of the following equations, giving your answers in exact form.

(i) $6\arcsin x - \pi = 0$. **[2]**

(ii) $\arcsin x = \arccos x$. **[2]**

7 **(i)** The function $\mathrm{f}(x)$ is defined by

$$\mathrm{f}(x) = \frac{1-x}{1+x},\ x \neq -1.$$

Show that $\mathrm{f}(\mathrm{f}(x)) = x$.

Hence write down $\mathrm{f}^{-1}(x)$. **[3]**

(ii) The function $\mathrm{g}(x)$ is defined for all real x by

$$\mathrm{g}(x) = \frac{1-x^2}{1+x^2}.$$

Prove that $\mathrm{g}(x)$ is even. Interpret this result in terms of the graph of $y = \mathrm{g}(x)$. **[3]**

Section B (36 marks)

8

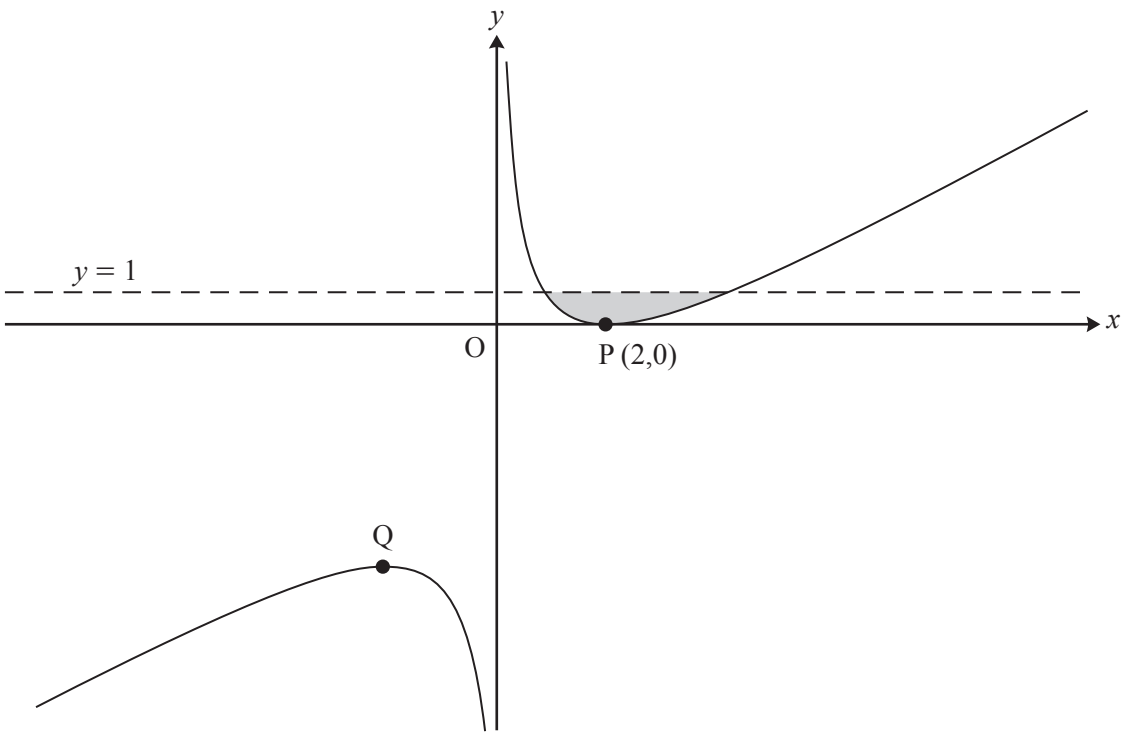

Fig. 8

Fig. 8 shows the line $y = 1$ and the curve $y = \mathrm{f}(x)$, where $\mathrm{f}(x) = \dfrac{(x-2)^2}{x}$. The curve touches the x-axis at P(2, 0) and has another turning point at the point Q.

(i) Show that $\mathrm{f}'(x) = 1 - \dfrac{4}{x^2}$, and find $\mathrm{f}''(x)$.

Hence find the coordinates of Q and, using $\mathrm{f}''(x)$, verify that it is a maximum point. **[7]**

(ii) Verify that the line $y = 1$ meets the curve $y = \mathrm{f}(x)$ at the points with x-coordinates 1 and 4. Hence find the exact area of the shaded region enclosed by the line and the curve. **[6]**

The curve $y = \mathrm{f}(x)$ is now transformed by a translation with vector $\begin{pmatrix} -1 \\ -1 \end{pmatrix}$. The resulting curve has equation $y = \mathrm{g}(x)$.

(iii) Show that $\mathrm{g}(x) = \dfrac{x^2 - 3x}{x+1}$. **[3]**

(iv) Without further calculation, write down the value of $\int_0^3 \mathrm{g}(x)\,\mathrm{d}x$, justifying your answer. **[2]**

9

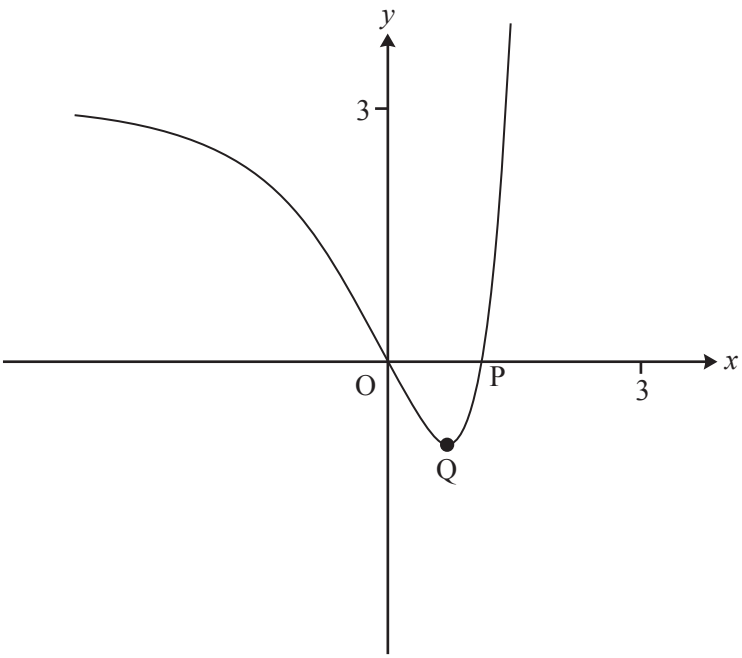

Fig. 9

Fig. 9 shows the curve $y = \mathrm{f}(x)$, where

$$\mathrm{f}(x) = (\mathrm{e}^x - 2)^2 - 1, \ x \in \mathbb{R}.$$

The curve crosses the x-axis at O and P, and has a turning point at Q.

(i) Find the exact x-coordinate of P. **[2]**

(ii) Show that the x-coordinate of Q is $\ln 2$ and find its y-coordinate. **[4]**

(iii) Find the exact area of the region enclosed by the curve and the x-axis. **[5]**

The domain of $\mathrm{f}(x)$ is now restricted to $x \geqslant \ln 2$.

(iv) Find the inverse function $\mathrm{f}^{-1}(x)$. Write down its domain and range, and sketch its graph on the copy of Fig. 9. **[7]**

END OF QUESTION PAPER

© OCR 2015

BLANK PAGE

BLANK PAGE

OCR
Oxford Cambridge and RSA

Copyright Information

OCR is committed to seeking permission to reproduce all third-party content that it uses in its assessment materials. OCR has attempted to identify and contact all copyright holders whose work is used in this paper. To avoid the issue of disclosure of answer-related information to candidates, all copyright acknowledgements are reproduced in the OCR Copyright Acknowledgements Booklet. This is produced for each series of examinations and is freely available to download from our public website (www.ocr.org.uk) after the live examination series.

If OCR has unwittingly failed to correctly acknowledge or clear any third-party content in this assessment material, OCR will be happy to correct its mistake at the earliest possible opportunity.

For queries or further information please contact the Copyright Team, First Floor, 9 Hills Road, Cambridge CB2 1GE.

OCR is part of the Cambridge Assessment Group; Cambridge Assessment is the brand name of University of Cambridge Local Examinations Syndicate (UCLES), which is itself a department of the University of Cambridge.

© OCR 2015