OCR
Oxford Cambridge and RSA

H

Wednesday 4 November 2015 – Morning

GCSE MATHEMATICS B

J567/03 Paper 3 (Higher Tier)

Candidates answer on the Question Paper.

OCR supplied materials:
None

Other materials required:
- Geometrical instruments
- Tracing paper (optional)

Duration: 1 hour 45 minutes

Candidate forename		Candidate surname	

Centre number						Candidate number				

INSTRUCTIONS TO CANDIDATES

- Write your name, centre number and candidate number in the boxes above. Please write clearly and in capital letters.
- Use black ink. HB pencil may be used for graphs and diagrams only.
- Answer **all** the questions.
- Read each question carefully. Make sure you know what you have to do before starting your answer.
- Your answers should be supported with appropriate working. Marks may be given for a correct method even if the answer is incorrect.
- Write your answer to each question in the space provided. Additional paper may be used if necessary but you must clearly show your candidate number, centre number and question number(s).
- Do **not** write in the bar codes.

INFORMATION FOR CANDIDATES

- The number of marks is given in brackets **[ ]** at the end of each question or part question.
- The quality of written communication is assessed in questions marked with an asterisk (*).
- The total number of marks for this paper is **100**.
- This document consists of **24** pages. Any blank pages are indicated.

WARNING
No calculator can be used for this paper

© OCR 2015 [500/7923/2]
DC (ST/SW) 102453/4
OCR is an exempt Charity

Formulae Sheet: Higher Tier

Area of trapezium $= \frac{1}{2}(a + b)h$

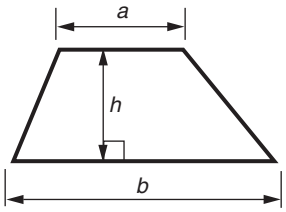

Volume of prism = (area of cross-section) × length

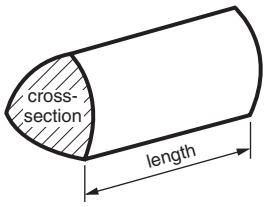

In any triangle *ABC*

Sine rule $\dfrac{a}{\sin A} = \dfrac{b}{\sin B} = \dfrac{c}{\sin C}$

Cosine rule $a^2 = b^2 + c^2 - 2bc\cos A$

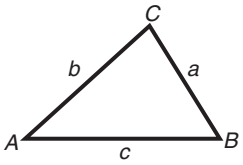

Area of triangle $= \frac{1}{2}ab\sin C$

Volume of sphere $= \frac{4}{3}\pi r^3$

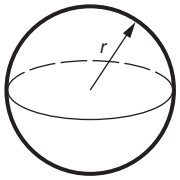

Surface area of sphere $= 4\pi r^2$

Volume of cone $= \frac{1}{3}\pi r^2 h$

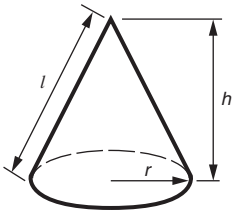

Curved surface area of cone $= \pi r l$

The Quadratic Equation

The solutions of $ax^2 + bx + c = 0$,
where $a \neq 0$, are given by

$$x = \frac{-b \pm \sqrt{(b^2 - 4ac)}}{2a}$$

PLEASE DO NOT WRITE ON THIS PAGE

© OCR 2015

Answer **all** the questions.

1

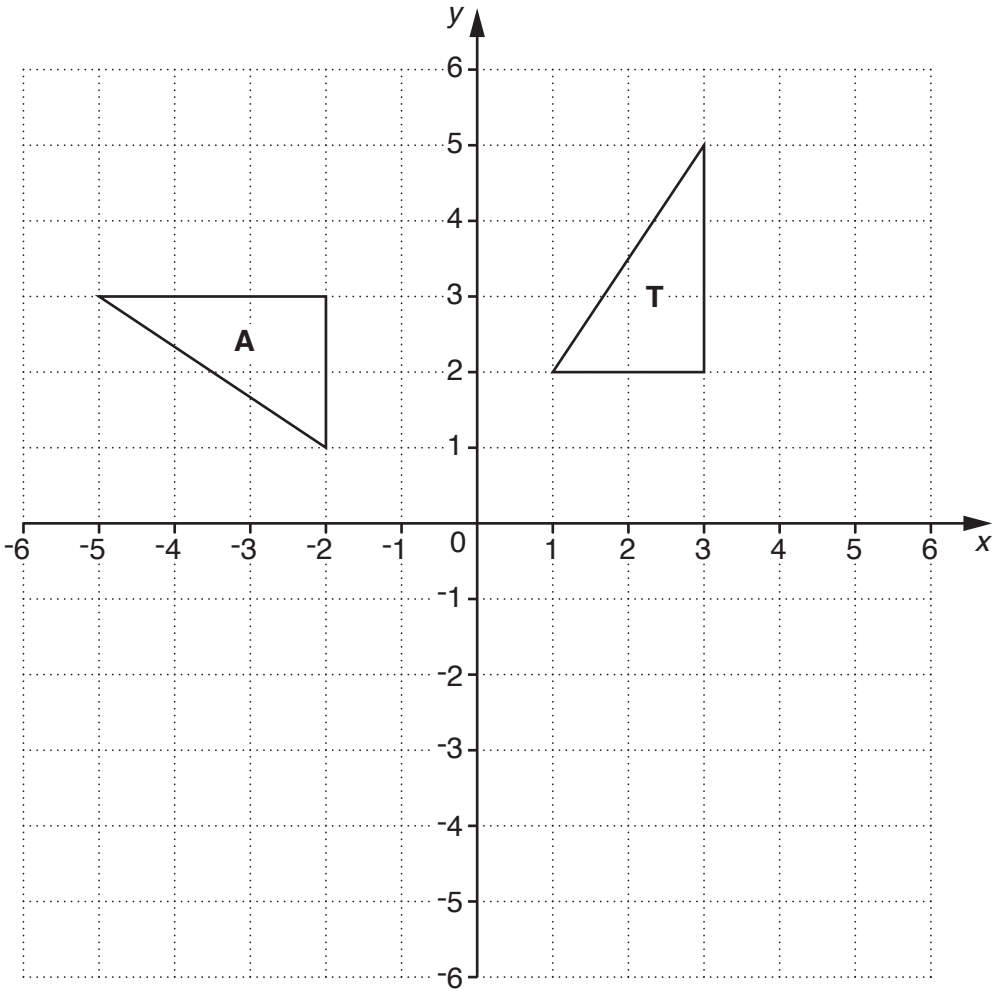

The diagram shows two triangles on a square grid.

(a) Translate triangle **T** by the vector $\begin{pmatrix} 2 \\ -4 \end{pmatrix}$.

Label the image **P**. **[2]**

(b) Rotate triangle **T** through 180° about centre (-1, 0).

Label the image **R**. **[2]**

(c) Describe the **single** transformation that maps triangle **T** onto triangle **A**.

..... **[3]**

© OCR 2015

2 Here are the first four terms of a sequence.

11 19 27 35

Write an expression for the nth term of this sequence.

..... **[2]**

3 **(a)** Harry makes a pastry mixture using butter and flour in the ratio 1 : 2.

Work out how much butter he needs to make 600 g of the mixture.

(a) ..... g **[2]**

(b) Pru makes a croissant mixture using butter and flour in the ratio 4 : 5.

Work out how much butter she needs to mix with 200 g of flour.

(b) ..... g **[2]**

© OCR 2015

4 **(a)** Find the value of $4x^2 - 3$ when

(i) $x = 5$,

(a)(i) ..... **[1]**

(ii) $x = {}^{-}10$.

(ii) ..... **[1]**

(b) Multiply out the brackets.

$10(2x + 5)$

(b) ..... **[1]**

(c) Factorise.

$5a + 20$

(c) ..... **[1]**

(d) Solve.

$5x - 7 = 3x + 16$

(d) $x =$ ..... **[3]**

© OCR 2015

(e) Rearrange $y = 5x^2 - 3$ to make x the subject.

(e) ..... **[3]**

© OCR 2015

5

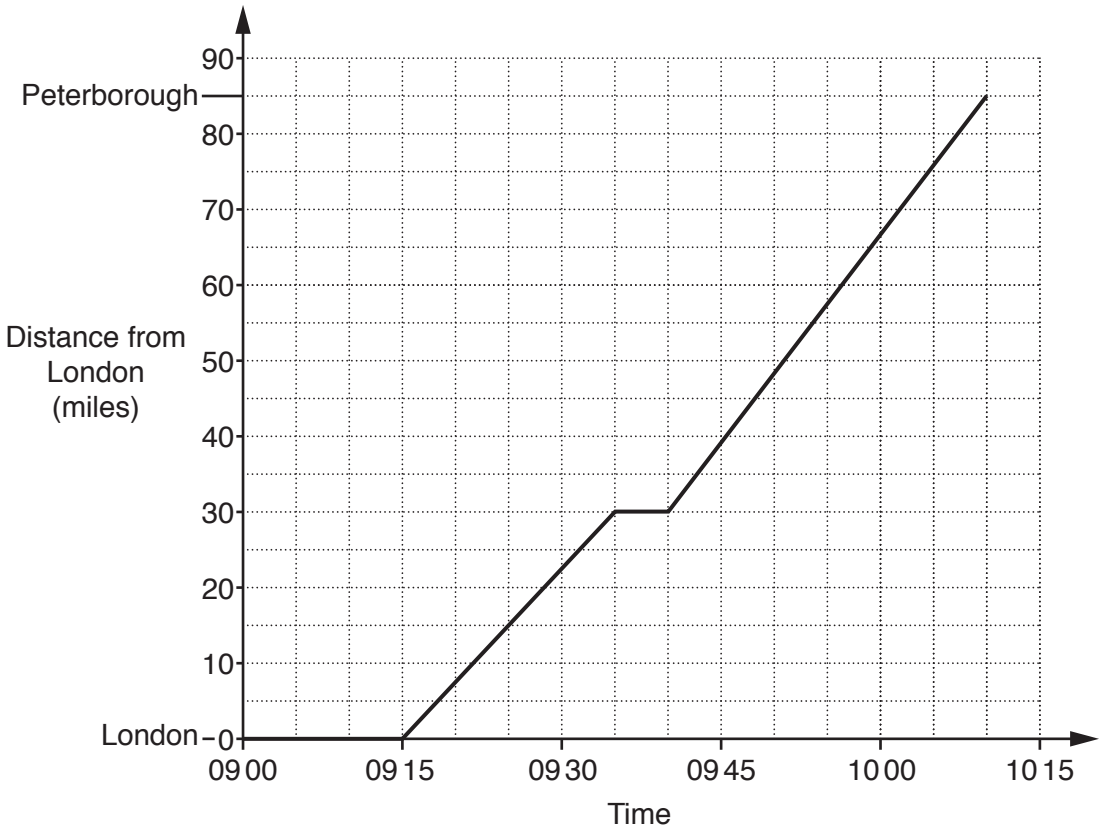

The graph shows the journey of a train from London to Peterborough.
On the journey the train makes a stop at Stevenage.

Use the graph to answer these questions.

(a) What time does the train arrive at Stevenage?

(a) ..... **[1]**

(b) Work out the average speed of the train between Stevenage and Peterborough.
Give your answer in miles per hour.

(b) ..... mph **[2]**

(c) Another train leaves Peterborough at 09 25 and takes 45 minutes to get to London.
It travels at a constant speed.

Show this on the graph. **[2]**

(d) At what time do the two trains pass each other?

(d) ..... **[1]**

© OCR 2015

6 The mean of a, b, c is 5.

Find an expression for the mean of b and c in terms of a.

..... **[3]**

7 In the table there are five statements.

The statements are true for some numbers and false for other numbers.

For each statement give an example for which it is true and an example for which it is false.
Choose numbers which are between 0 and 20.
The first one has been done for you.

Statement	**True**	**False**
Prime numbers are odd.	5	2
The square of a number is larger than the number.	.....	.....
The highest common factor (HCF) of **two numbers** is smaller than both numbers.	..... and	..... and .....
A number has an even number of factors.	.....	.....
The reciprocal of a number is smaller than the number.	.....	.....

[4]

© OCR 2015

8

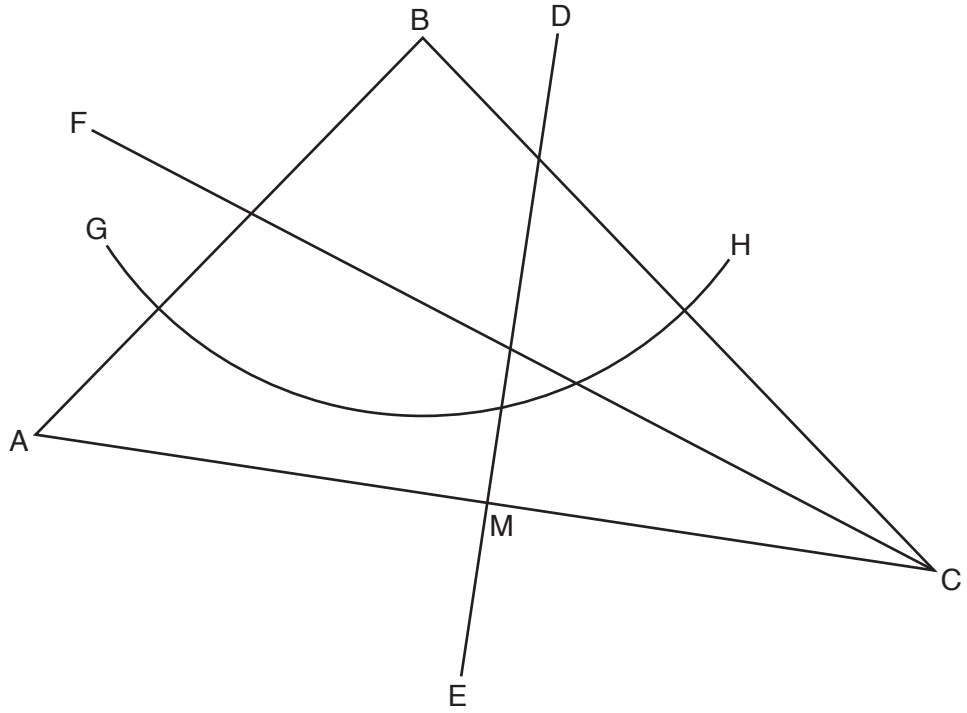

The diagram shows triangle ABC.
M is the midpoint of AC.
DE intersects AC at right angles.
CF bisects angle ACB.
Arc GH is part of the circle with centre B and radius 5 cm.

(a) Complete this statement for the line DE.

DE is the .... of AC. **[2]**

(b) Shade the region inside triangle ABC which is:

- nearer to A than C
- nearer to AC than to BC
- no further than 5 cm from B. **[2]**

© OCR 2015

9

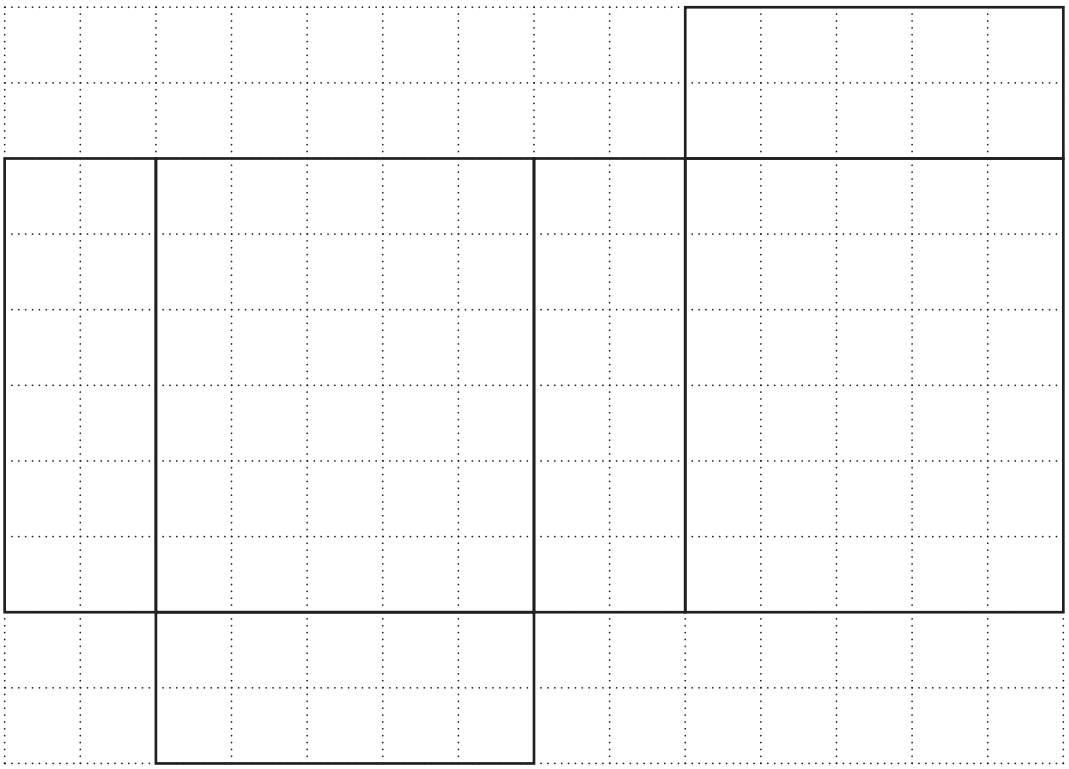

A net of a cuboid is drawn on a one-centimetre square grid.

Work out the volume of the cuboid.
Give the units of your answer.

.... **[3]**

© OCR 2015

10 Mustafa carries out a consumer survey in his town.

(a) He wants to find out the ages of the people in his survey.

Criticise each of the following two questions.

(i)

How old are you?

Write your age in the box. Age = ☐

.....

..... **[1]**

(ii)

What is your age?
Put a tick in the correct box.

☐ 0–20 ☐ 20–40 ☐ 40–60 ☐ over 60

.....

..... **[1]**

(b) Mustafa wants to find out how many pints of milk each household buys in a week.

Write a question he could use and include suitable option boxes.
Use 20 pints as the maximum number in a week. **[2]**

© OCR 2015

11

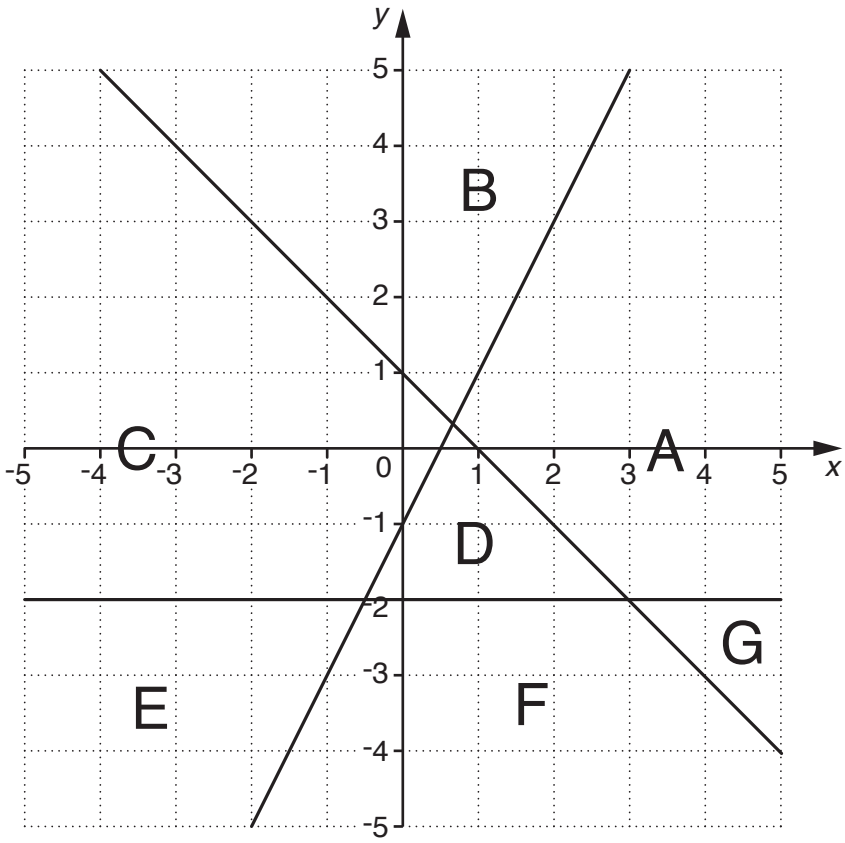

A, B, C, D, E, F and G represent regions.

(a) Which of these regions satisfy the inequality $y \geqslant 2x - 1$?

(a) ..... **[1]**

(b) Region A is defined by three inequalities.
One of these is $y \geqslant {}^{-}2$.

Write down the other two inequalities.

(b) .....

..... **[3]**

© OCR 2015

12

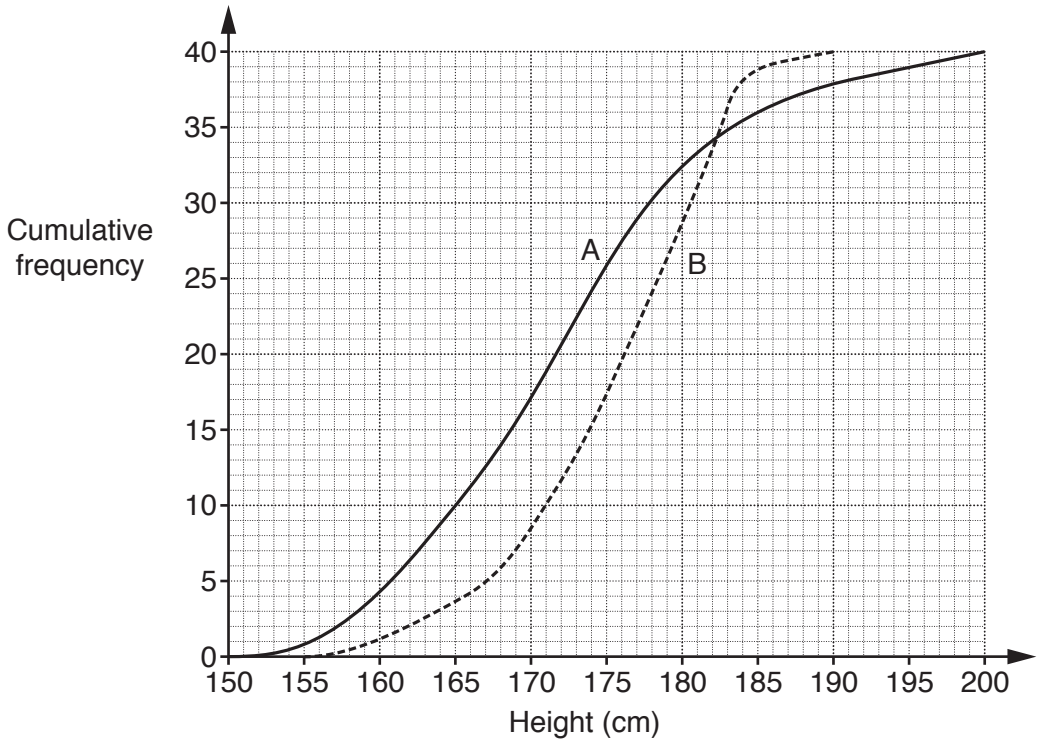

* The cumulative frequency graph summarises the heights of two groups of people, group A and group B.

Write a short report comparing the heights of the two groups.
Show the evidence you used to reach your conclusions.

.....

.....

.....

.....

.....

.....

.....

.....

.....

.....

.....

..... **[5]**

© OCR 2015

13

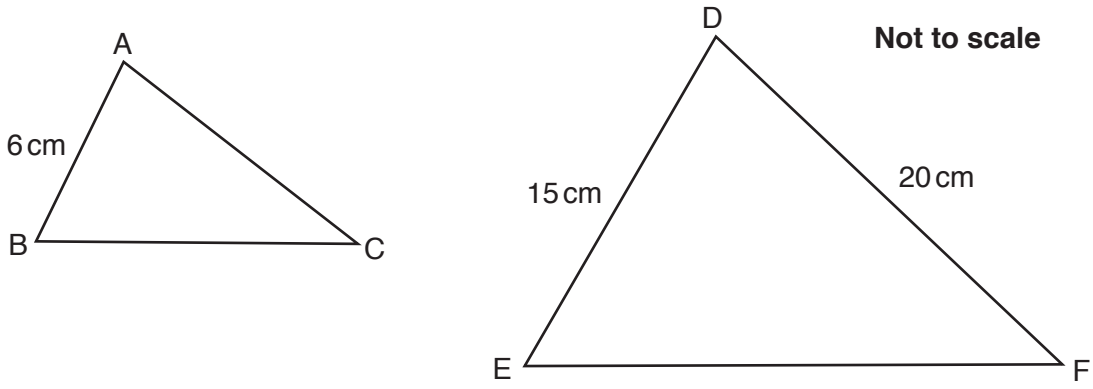

Triangles ABC and DEF are similar.

Work out the length of AC.

..... cm **[3]**

© OCR 2015

14 **(a)** Factorise.

$x^2 - 100$

(a) ..... **[1]**

(b) Solve by factorisation.

$x^2 + 21x - 100 = 0$

(b) ..... **[3]**

(c) Write as a single fraction, simplifying your answer.

$$\frac{8}{x-3} + \frac{2}{x+5}$$

(c) ..... **[3]**

© OCR 2015

15 Gemma has 8 playing cards: 6, 7, 8, 9, 10, Jack, Queen and King.
The Jack, Queen and King are called picture cards.
She mixes the cards up and picks two cards at random and keeps them both.

(a)

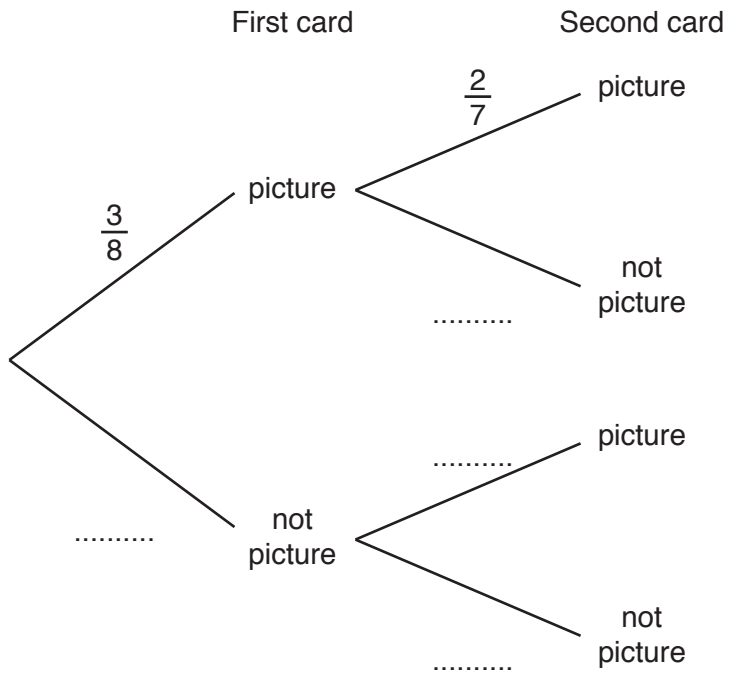

Complete the tree diagram below.

[2]

(b) Work out the probability that at least one of her two cards is a picture card.

(b) ..... **[3]**

© OCR 2015

16 The point (6, 4) is translated to the point (166, 74) using two translations.

The first translation is by vector $h\begin{pmatrix}3\\2\end{pmatrix}$.

The second translation is by vector $k\begin{pmatrix}4\\-1\end{pmatrix}$.

Work out the values of h and k.

$h =$ .....

$k =$ ..... **[5]**

© OCR 2015

17

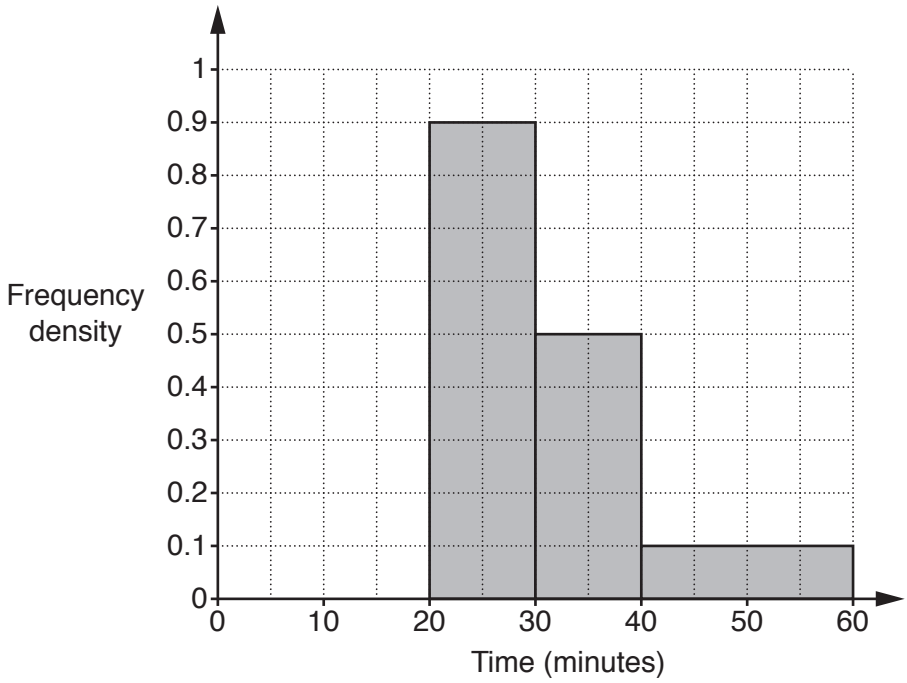

Isobel gives a puzzle to some people and records how long they take to solve it.
Some of her results are summarised in the histogram.

(a) Four people took 20 minutes or less to solve it.

Complete the histogram. **[1]**

(b) Work out the percentage of the people who took 30 minutes or more.

(b) ..... % **[4]**

© OCR 2015

18 Work out, giving your answers in standard form.

(a) $(6.8 \times 10^4) \div (2 \times 10^{-3})$

(a) ..... **[2]**

(b) $(3 \times 10^4) \times (4 \times 10^5)$

(b) ..... **[2]**

19 **(a)** Work out.

$$16^{-\frac{3}{2}}$$

(a) ..... **[3]**

(b) Write as a fraction in its simplest form.

$$0.\dot{5}0\dot{4}$$

(b) ..... **[3]**

© OCR 2015

20 y is inversely proportional to the square of x.
$y = 10$ when $x = 5$.

Express y in terms of x.

..... **[3]**

© OCR 2015

21

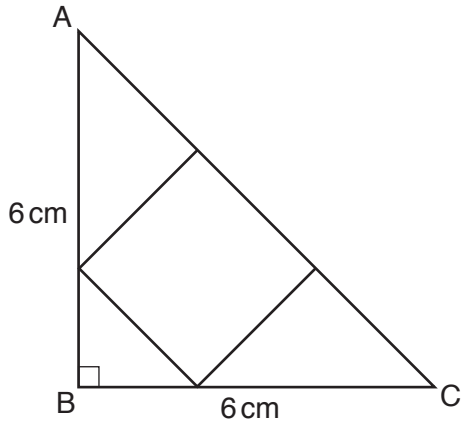

The diagram shows an isosceles right-angled triangle ABC.
AB = BC = 6 cm
A square is drawn inside the triangle so that its corners are on the three sides as shown in the diagram.

(a) Show that the side of the square is $2\sqrt{2}$.
Show your working clearly. **[5]**

(b) Work out the area of the square in its simplest form.

(b) ..... cm^2 **[1]**

END OF QUESTION PAPER

© OCR 2015

BLANK PAGE

PLEASE DO NOT WRITE ON THIS PAGE

© OCR 2015

BLANK PAGE

PLEASE DO NOT WRITE ON THIS PAGE

© OCR 2015

PLEASE DO NOT WRITE ON THIS PAGE

OCR
Oxford Cambridge and RSA

Copyright Information

OCR is committed to seeking permission to reproduce all third-party content that it uses in its assessment materials. OCR has attempted to identify and contact all copyright holders whose work is used in this paper. To avoid the issue of disclosure of answer-related information to candidates, all copyright acknowledgements are reproduced in the OCR Copyright Acknowledgements Booklet. This is produced for each series of examinations and is freely available to download from our public website (www.ocr.org.uk) after the live examination series.

If OCR has unwittingly failed to correctly acknowledge or clear any third-party content in this assessment material, OCR will be happy to correct its mistake at the earliest possible opportunity.

For queries or further information please contact the Copyright Team, First Floor, 9 Hills Road, Cambridge CB2 1GE.

OCR is part of the Cambridge Assessment Group; Cambridge Assessment is the brand name of University of Cambridge Local Examinations Syndicate (UCLES), which is itself a department of the University of Cambridge.

© OCR 2015