OCR GCSE (9-1) Mathematics recalling trigonometric ratios guide – print off and stick in student books!

FOR GCSE (9–1) MATHEMATICS . . .

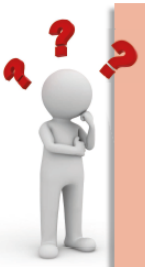

Do you know the exact value of $\sin\theta$ and $\cos\theta$ for $\theta = 0°, 30°, 45°, 60°$ and $90°$?

Do you know the exact values of $\tan\theta$ for $\theta = 0°, 30°, 45°$ and $60°$?

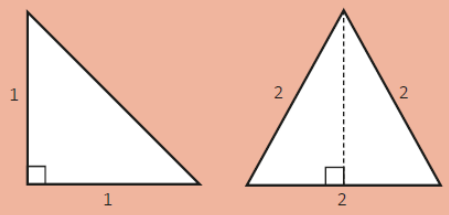

Can you use the diagrams and rules below to find the exact values you need to remember?

Pythagoras' theorem
$a^2 + b^2 = c^2$

$\sin\theta = \frac{\text{opp}}{\text{hyp}}$

$\cos\theta = \frac{\text{adj}}{\text{hyp}}$

$\tan\theta = \frac{\text{opp}}{\text{adj}}$

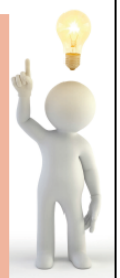

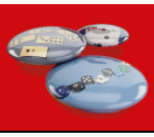

Is there a pattern to the exact values below that could help you remember them?

$\sin 0° = \frac{\sqrt{0}}{2} = 0$	$\cos 0° = \frac{\sqrt{4}}{2} = 1$	$\tan 0° = 0$
$\sin 30° = \frac{\sqrt{1}}{2} = \frac{1}{2}$	$\cos 30° = \frac{\sqrt{3}}{2}$	$\tan 30° = \frac{\sqrt{3}}{3}$
$\sin 45° = \frac{\sqrt{2}}{2}$	$\cos 45° = \frac{\sqrt{2}}{2}$	$\tan 45° = \frac{\sqrt{3}}{\sqrt{3}} = 1$
$\sin 60° = \frac{\sqrt{3}}{2}$	$\cos 60° = \frac{\sqrt{1}}{2} = \frac{1}{2}$	$\tan 60° = \frac{\sqrt{3}}{1}$
$\sin 90° = \frac{\sqrt{4}}{2} = 1$	$\cos 90° = \frac{\sqrt{0}}{2} = 0$	

GCSE (9–1) MATHEMATICS

Helping you succeed

OCR
Oxford Cambridge and RSA

FOR GCSE (9–1) MATHEMATICS . . .

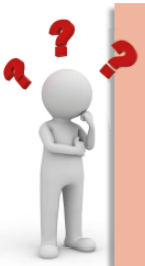

Do you know the exact value of $\sin\theta$ and $\cos\theta$ for $\theta = 0°, 30°, 45°, 60°$ and $90°$?

Do you know the exact values of $\tan\theta$ for $\theta = 0°, 30°, 45°$ and $60°$?

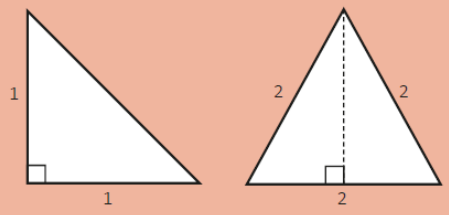

Can you use the diagrams and rules below to find the exact values you need to remember?

Pythagoras' theorem
$a^2 + b^2 = c^2$

$\sin\theta = \frac{\text{opp}}{\text{hyp}}$

$\cos\theta = \frac{\text{adj}}{\text{hyp}}$

$\tan\theta = \frac{\text{opp}}{\text{adj}}$

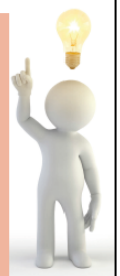

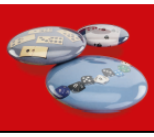

Is there a pattern to the exact values below that could help you remember them?

$\sin 0° = \frac{\sqrt{0}}{2} = 0$	$\cos 0° = \frac{\sqrt{4}}{2} = 1$	$\tan 0° = 0$
$\sin 30° = \frac{\sqrt{1}}{2} = \frac{1}{2}$	$\cos 30° = \frac{\sqrt{3}}{2}$	$\tan 30° = \frac{\sqrt{3}}{3}$
$\sin 45° = \frac{\sqrt{2}}{2}$	$\cos 45° = \frac{\sqrt{2}}{2}$	$\tan 45° = \frac{\sqrt{3}}{\sqrt{3}} = 1$
$\sin 60° = \frac{\sqrt{3}}{2}$	$\cos 60° = \frac{\sqrt{1}}{2} = \frac{1}{2}$	$\tan 60° = \frac{\sqrt{3}}{1}$
$\sin 90° = \frac{\sqrt{4}}{2} = 1$	$\cos 90° = \frac{\sqrt{0}}{2} = 0$	

GCSE (9–1) MATHEMATICS

Helping you succeed

OCR
Oxford Cambridge and RSA