Oxford Cambridge and RSA

Wednesday 5 June 2019 – Afternoon

GCSE (9–1) Geography A (Geographical Themes)

J383/02 The World Around Us

Resource Booklet

Time allowed: 1 hour

INFORMATION
- The questions tell you which resources you need to use.
- This document consists of **4** pages. Any blank pages are indicated.

INSTRUCTION TO EXAMS OFFICER/INVIGILATOR
- Do not send this Resource Booklet for marking, it should be retained in the centre or recycled. Please contact OCR Copyright should you wish to re-use this document.

CONTENTS OF RESOURCE BOOKLET
- Fig. 1 – Global distribution of tropical rainforests.
- Fig. 2 – Tropical rainforest water cycle.
- Fig. 3 – Climate change cartoon.

© OCR 2019 [601/8310/X]
DC (JP/SW) 172013/3
OCR is an exempt Charity

Fig. 1 – Global distribution of tropical rainforests.

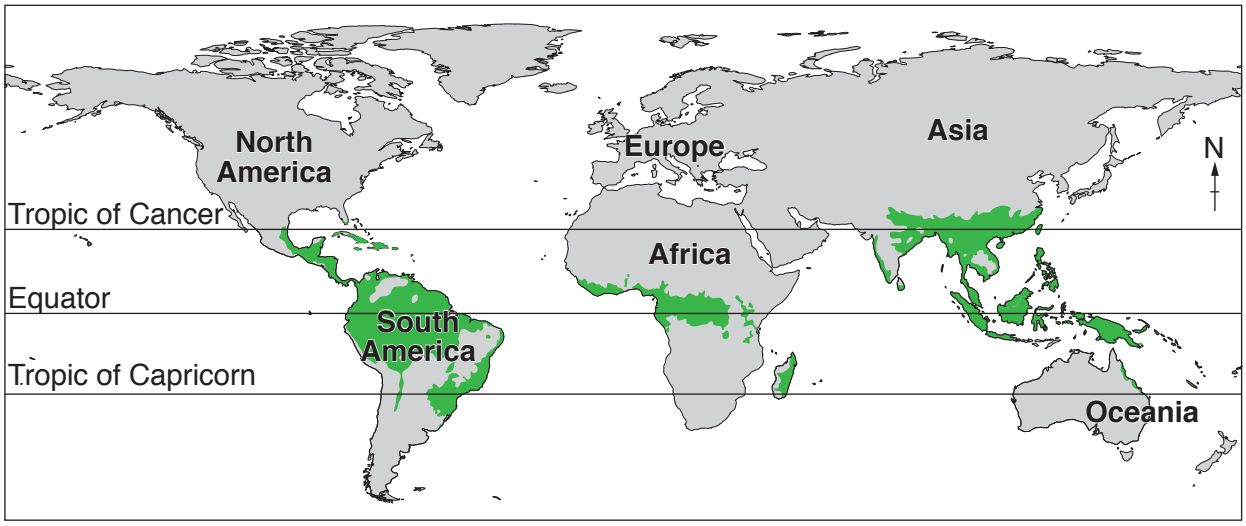

Key

= areas of tropical rainforest

Fig. 2 – Tropical rainforest water cycle.

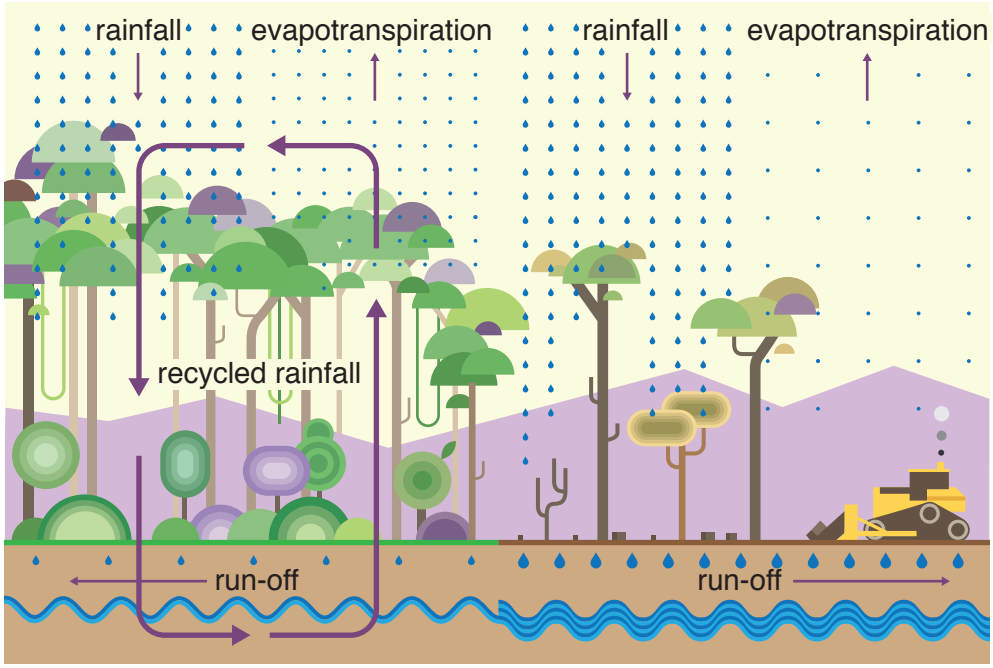

© OCR 2019

Fig. 3 – Climate change cartoon.

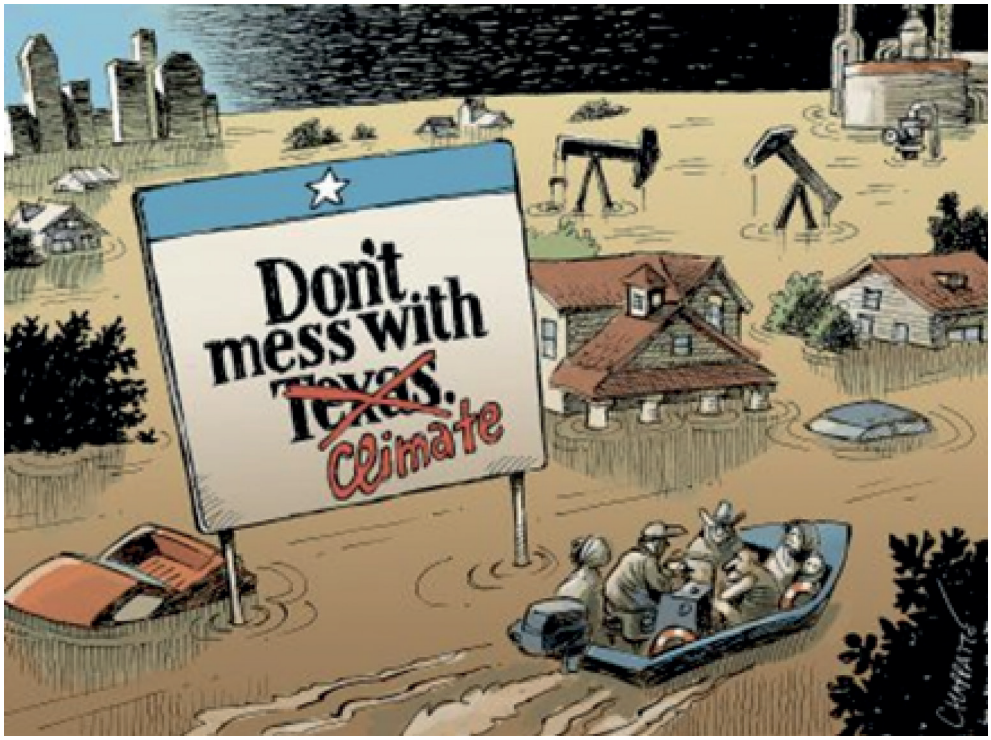

OCR
Oxford Cambridge and RSA

Copyright Information

OCR is committed to seeking permission to reproduce all third-party content that it uses in its assessment materials. OCR has attempted to identify and contact all copyright holders whose work is used in this paper. To avoid the issue of disclosure of answer-related information to candidates, all copyright acknowledgements are reproduced in the OCR Copyright Acknowledgements Booklet. This is produced for each series of examinations and is freely available to download from our public website (www.ocr.org.uk) after the live examination series.

If OCR has unwittingly failed to correctly acknowledge or clear any third-party content in this assessment material, OCR will be happy to correct its mistake at the earliest possible opportunity.

For queries or further information please contact The OCR Copyright Team, The Triangle Building, Shaftesbury Road, Cambridge CB2 8EA.

OCR is part of the Cambridge Assessment Group; Cambridge Assessment is the brand name of University of Cambridge Local Examinations Syndicate (UCLES), which is itself a department of the University of Cambridge.