OCR
Oxford Cambridge and RSA

CAMBRIDGE TECHNICALS LEVEL 3 (2016)

Examiners' report

ENGINEERING

05822–05825, 05873

Cambridge TECHNICALS

Unit 4 Summer 2019 series

Version 1

Contents

Introduction 3
Paper Unit 4 series overview 4
Question 1 (a) (i) 5
Question 1 (a) (ii) 5
Question 1 (a) (iii) 6
Question 1 (b) (i), (ii), (iii) and (iv) 7
Question 1 (b) (v) 8
Question 2 (a) 8
Question 2 (b) (i) 9
Question 2 (b) (ii), (iii) and (iv) 10
Question 3 (a) 11
Question 3 (b) 12
Question 3 (c) (i) 12
Question 3 (c) (ii) 13
Question 3 (c) (iii) 13
Question 4 (a) (i) 13
Question 4 (a) (ii) 14
Question 4 (a) (iii) 14
Question 4 (a) (iv) 14
Question 4 (b) 15
Question 5 (a) 15
Question 5 (b) 16
Question 5 (c) 16
Question 5 (d) 16
Question 5 (e) 17
Question 6 17
Copyright information 18

© OCR 2019

Introduction

Our examiners' reports are produced to offer constructive feedback on candidates' performance in the examinations. They provide useful guidance for future candidates. The reports will include a general commentary on candidates' performance, identify technical aspects examined in the questions and highlight good performance and where performance could be improved. The reports will also explain aspects which caused difficulty and why the difficulties arose, whether through a lack of knowledge, poor examination technique, or any other identifiable and explainable reason.

Where overall performance on a question/question part was considered good, with no particular areas to highlight, these questions have not been included in the report. A full copy of the question paper can be downloaded from OCR.

Note to Centres

There were a number of centres who had selected an invalid combination of units or had claimed the wrong units for a candidate that prevented overall qualifications results being issued. Please note that it is the responsibility of the centre to check that correct units have been entered for certification claims. OCR cannot guarantee that the issuing of results in these circumstances will meet deadlines for UCAS confirmation.

Sector Update

Two key changes have occurred in relation to the Level 3 Technicals qualifications, both in relation to the examined units; firstly, an additional re-sit has been allowed, so candidates can have two further attempts at an examined unit if they wish to improve their result from the first attempt made. And secondly, a 'near pass' R grade has been introduced, which enables candidates who do not pass but achieve sufficient marks to gain some points for their examined unit outcome, which may mean that it is not necessary to re-sit the exam.

Would you prefer a Word version?

Did you know that you can save this pdf as a Word file using Acrobat Professional?

Simply click on **File** > **Save As Other . . .** and select **Microsoft Word**

(If you have opened this PDF in your browser you will need to save it first. Simply right click anywhere on the page and select ***Save as . . .*** to save the PDF. Then open the PDF in Acrobat Professional.)

If you do not have access to Acrobat Professional there are a number of **free** applications available that will also convert PDF to Word (search for *pdf to word* converter).

We value your feedback

We'd like to know your view on the resources we produce. By clicking on the icon above you will help us to ensure that our resources work for you.

© OCR 2019

Paper Unit 4 series overview

This paper assesses understanding of the principles of electrical engineering and digital and analogue electronic control systems. There was a continuation of the improvement in performance first noted in this examination in January 2019, evidenced, not least, by confidence in the use of the correct equations and formulae to deduce the right answers to calculations. There are some specific exceptions to this that are noted below.

Most successful topics	***Least successful topics***
• Candidates are demonstrating a greater confidence with scientific units. In general these are indicated in the answer line, or highlighted in the question text if candidates need to provide them. • The best results were only possible by a combination of careful calculation and a sound grounding in the principles involved. • Questions on digital electronics, Question 6, for instance, continue to be answered well, with a good knowledge of logic gates input/output, Boolean algebra and truth tables.	• The questions that required additional thought were the more descriptive ones for example, 3a, 4ai, and 4aiii. • Operational amplifier circuits and motors, Questions 3 and 5, exemplifying simple systems rather than fundamental principles were not handled so well. • Question 5 was the least successful overall, rescued by a couple of simple formula substitutions. • Unit prefixes, ms, μF, kΩ, etc. still pose challenges for some. • There was some increase in No Response and more candidates had not attempted some questions. Candidates should be encouraged to attempt all questions where time permits.

© OCR 2019

Question 1 (a) (i)

1

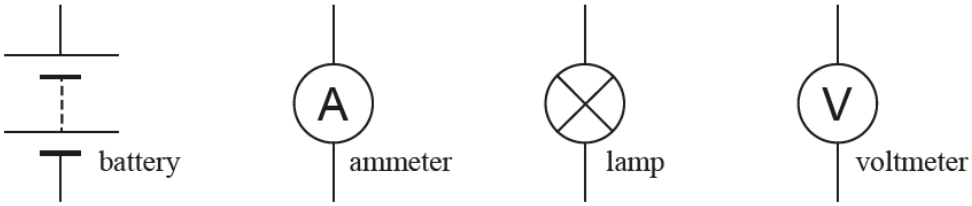

Fig. 1

[3]

(a) A student constructs a circuit with a battery, ammeter, voltmeter and filament lamp to measure the resistance of the lamp when the lamp is glowing.

(i) Draw the connections on Fig. 1 to make the lamp light and to measure the current and potential difference so that the resistance of the lamp can be calculated.

For this question, half the entry had the ammeter wired in parallel, rather than in series, with the lamp, thereby losing 1 mark.

Question 1 (a) (ii)

(ii) Calculate the resistance of the lamp when the voltmeter shows a reading of 12 V and the ammeter shows a reading of 80 mA.

resistance of lamp = ... Ω **[1]**

This question was mostly answered well except when the quality milli in mA was misinterpreted.

© OCR 2019

Question 1 (a) (iii)

(iii)

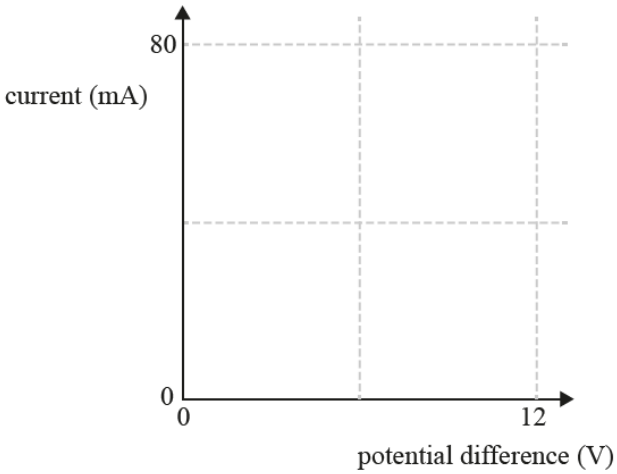

Fig. 2

[2]

Sketch a graph on the axes of Fig. 2 to show how the current in the lamp filament varies with potential difference.

While the graphs usually went correctly through the point (12,80) for one mark, a significant number also went through (6,40) rather than 'north' of it for the second mark.

© OCR 2019

Question 1 (b) (i), (ii), (iii) and (iv)

(b)

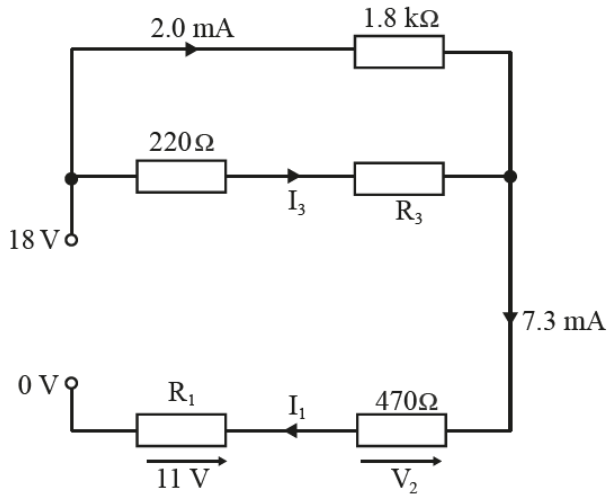

Fig. 3

A network of resistors is shown in Fig. 3.

(i) State the value of I_1.

I_1 = ... mA **[1]**

(ii) Calculate the value of I_3.

I_3 = ... mA **[1]**

(iii) Calculate the value of V_2.

V_2 = ... V **[1]**

(iv) Calculate the value of R_1.

R_1 = ... Ω **[1]**

Questions 1 (b) (i-iv) were answered well demonstrating a good basic understanding of Kirchhoff's Law.

© OCR 2019

Question 1 (b) (v)

(v) Calculate the value of R_3.

R_3 = ... Ω **[2]**

This was the least successful question on the paper, contrasting sharply with what had preceded it. This revealed a generally poor familiarity with correct sequencing of calculations.

Question 2 (a)

2

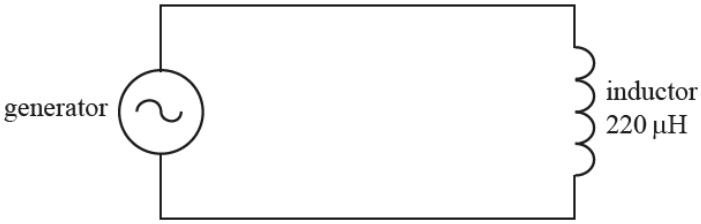

Fig. 4

A simple generator connected to an inductor is shown in Fig. 4.

(a) State the function of a simple generator.

.....

.....

..... **[2]**

This question was generally well attempted.

© OCR 2019

Question 2 (b) (i)

(b)

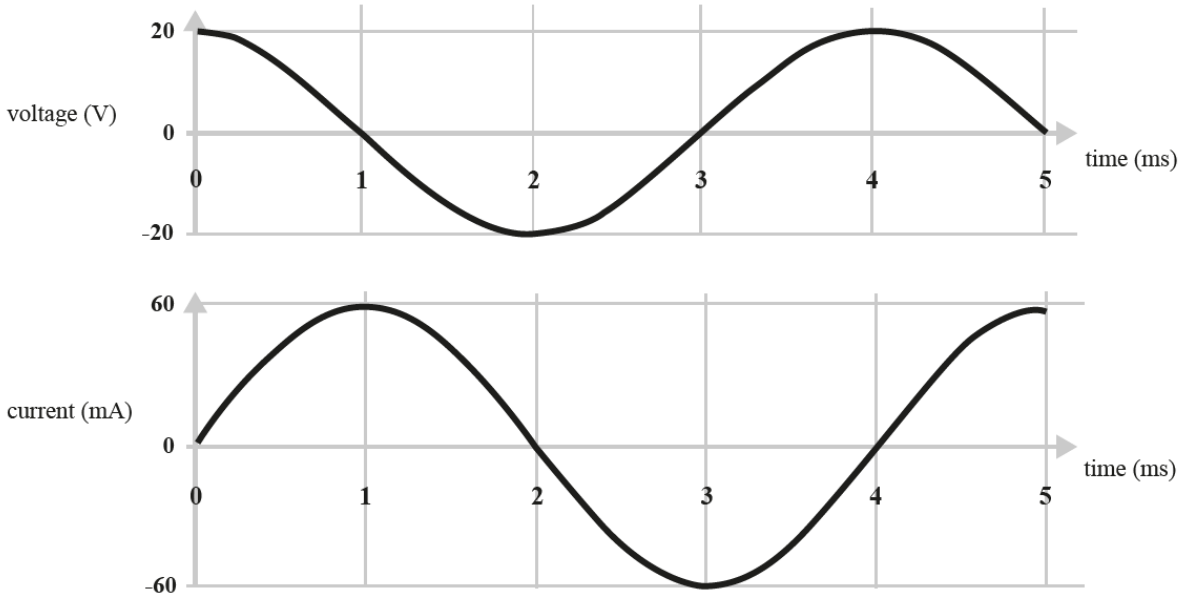

Fig. 5

The graphs of the voltage across the inductor and the current through the inductor are shown in Fig. 5.

(i) Use the graphs in Fig. 5 to find the frequency of the current in the inductor.

frequency = ... Hz **[1]**

There was a strong correlation between performance in this question and that for the paper overall. It seemed that many of the weaker candidates were unfamiliar with sinusoid theory.

© OCR 2019

Question 2 (b) (ii), (iii) and (iv)

(ii) Use the graphs in Fig. 5 to find the phase difference (in degrees) between the voltage across the inductor and the current in the inductor.

phase difference = ... ° **[1]**

(iii)

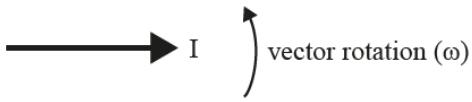

Complete the phasor diagram in Fig. 6 by adding the voltage vector to show the phase relationship between the voltage (V) and current (I) for the inductor in Fig. 4.
Label the voltage vector V.

[2]

Fig. 6

(iv) Calculate the reactance, X_L, of the inductor in Fig. 4.
Give the units for your answer.

X_L = ... **[3]**

In contrast to Question 2(b)(i), Questions 2(b)(ii-iv) were often answered more successfully.

© OCR 2019

Question 3 (a)

3

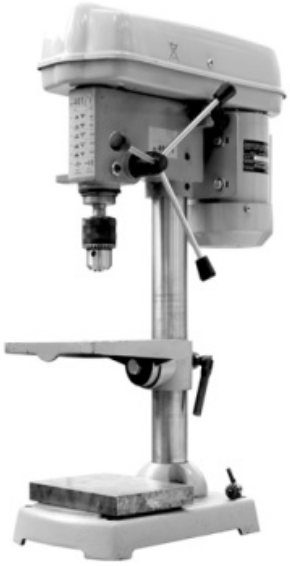

Fig. 7

Fig. 7 shows a workshop pillar drill that uses a shunt-wound DC motor.

(a) Suggest why the pillar drill uses a shunt-wound DC motor rather than a series-wound DC motor.

.....

.....

..... **[2]**

The majority of candidates did not identify that better control of speed/torque is available with a shunt wound motor. Among those who did, less than half associated this as advantageous when performing drilling operations, thereby only being awarded one mark for this question.

© OCR 2019

Question 3 (b)

(b)

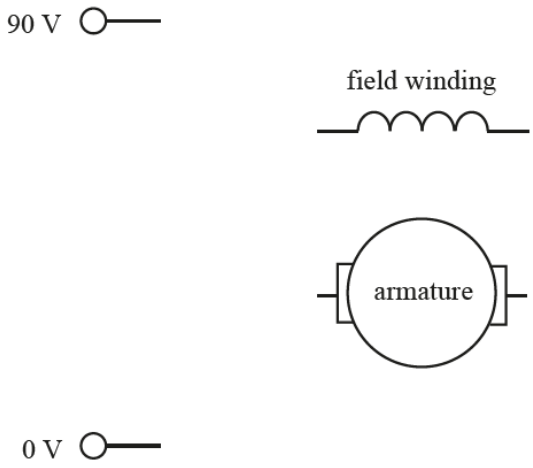

Fig. 8

[2]

Draw on Fig. 8 to show how the field winding and armature should be connected to a 90 V power supply in a shunt-wound DC motor.

For part (b) of Question 3, the majority of candidates were aware that the armature and the field winding were connected in parallel in a shunt-wound motor.

Question 3 (c) (i)

(c) The shunt-wound motor has a field winding resistance (R_f) of 333 Ω and an armature winding resistance (R_a) of 2.55 Ω.

(i) Calculate the resistance of the motor.

resistance of motor = ... Ω **[2]**

Few candidates were able to recognise that the total resistance of the motor should be calculated from the parallel combination of the armature resistance with the field resistance.

© OCR 2019

Question 3 (c) (ii)

(ii) Calculate the current in the field windings (I_f) when the motor is operated from a power supply of 90 V.

I_f = ... A **[1]**

Part (c)(ii) was nevertheless well answered despite candidates failing to understand fully the earlier parts of Question 3.

Question 3 (c) (iii)

(iii) The drill operates from a 90 V power supply (V).When the drill is running at high speed the armature current (I_a) is 0.606 A.

Calculate the EMF (E) produced by the motor.

E = ... V **[2]**

A substantial number of candidates made the same error regarding the choice of formula and chose V=E-IaRa instead of V=E+IaRa. In several cases the formula for Rt was also used. Irrespective of the formula chosen (correct or incorrect), there was evidence of being unable to rearrange the formula correctly.

Question 4 (a) (i)

4 This question is about power supplies.

(a) Most homes in the UK are supplied with electricity using a single-phase supply. Many factories and commercial properties have a three-phase supply.

(i) Give **one** advantage for three-phase power distribution.

.....

..... **[1]**

This was one of the least successfully answered questions on the paper, with a majority offering no response at all to this question.

© OCR 2019

Question 4 (a) (ii)

(ii) State the phase difference in degrees between any two phases of a three-phase system.

phase difference = ... ° **[1]**

This question was attempted with mixed success, with approximately half of candidates presenting the correct answer.

Question 4 (a) (iii)

(iii) Give **one** advantage for single-phase power distribution.

.....

..... **[1]**

This question also proved challenging and was out of the reach of the majority of candidates.

Question 4 (a) (iv)

(iv) Most homes are fitted with circuit breakers to protect the power supply and electrical components in the home.

Explain how a circuit breaker protects the power supply and electrical components.

.....

.....

.....

.....

.....

..... **[3]**

Most candidates were able to supply at least two essential points relating to how circuit breakers provide protection of the power supply and associated components.

© OCR 2019

Question 4 (b)

(b)

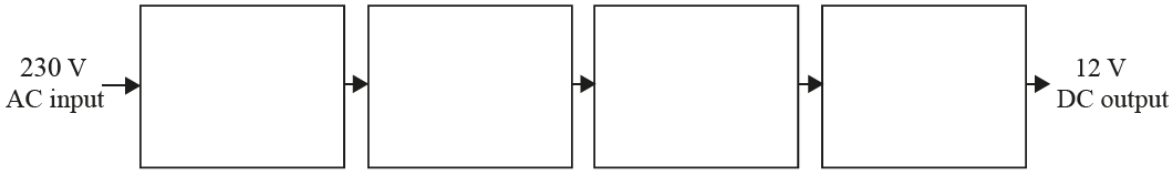

Fig. 9

[4]

Complete the block diagram of a stabilised power supply shown in Fig. 9.
Choose from the terms below.

rectifier **smoothing circuit** **stabilising circuit** **transformer** **T-type flip-flop**

This question was one of the most successfully attempted on the paper, and would have been more so were it not for a sizeable group that incorrectly interchanged the smoothing circuit and the stabilising circuit.

Question 5 (a)

5 This question is about operational amplifiers.

(a) Complete the paragraph below using the most appropriate word in each gap.
Choose words from the following list.
Each word may be used once, more than once or not at all.

D-type **high** **low** **series-wound** **single-ended**

An operational amplifier (op-amp) is a DC-coupled voltage amplifier with a ..... open loop gain. Op-amps have a ..... input impedance. Op-amps have a ..... output impedance.

[3]

Approximately one-third of candidates were able to secure all three correct responses to this question.

© OCR 2019

Question 5 (b)

(b)

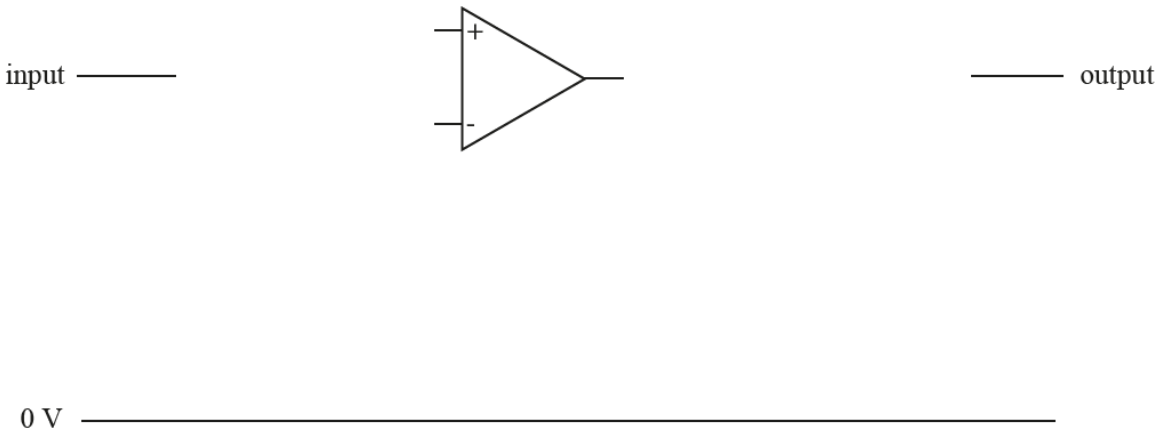

Fig. 10

[4]

Complete the circuit diagram of a non-inverting amplifier by adding resistors and connections to Fig. 10.

Unfortunately, only a one-quarter of candidates scored 3 or 4 marks for this question. Two marks could be earned without correctly characterising the amplifier circuit diagram as non-inverting.

Question 5 (c)

(c) Calculate the values of the resistors needed to produce a voltage gain of +4.

Use the equation $\text{Voltage Gain} = \frac{V_{out}}{V_{in}} = 1 + \frac{R_F}{R_2}$

R_F = ... Ω

R_2 = ... Ω

[1]

This question required a simple formula substitution to correctly determine the two resistor values.

Question 5 (d)

(d) Write the values of R_F and R_2 next to the correct resistors you have drawn on Fig. 10.

[1]

Success in this question partly relied on the circuit presented in Question 5 (b) resembling a non-inverting amplified circuit.

© OCR 2019

Question 5 (e)

(e) Calculate the input voltage of the circuit in Fig. 10 when the output voltage is 10 V.

input voltage = ... V **[1]**

This question was generally answered well and required candidates to have an understanding of the term 'gain'.

Question 6

6 This question is about digital electronics.

(a) Draw the circuit symbol for a NOR gate. Label the inputs **A** and **B** and label the output **Q**.

[1]

(b) Complete the truth table for a NOR gate.

A	B	Q

[2]

(c) Put a ring around the correct Boolean expression for a NOR gate.

$Q = A + B$ $\quad Q = \overline{A + B}$ $\quad Q = A \cdot B$ $\quad Q = \overline{A \cdot B}$ $\quad Q = A \oplus B$

[1]

(d)

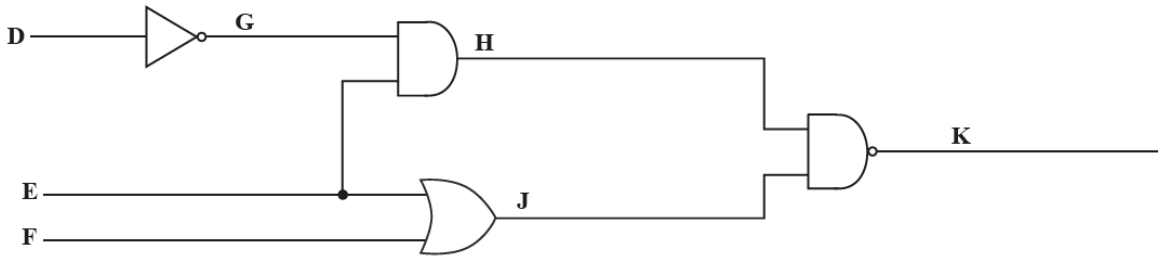

Fig. 11

Fig. 11 shows a logic gate circuit.

© OCR 2019

Complete the truth table for the circuit in Fig. 11.

D	E	F	G	H	J	K
0	0	0				
0	0	1				
0	1	0				
0	1	1				
1	0	0				
1	0	1				
1	1	0				
1	1	1				

[4]

(e)

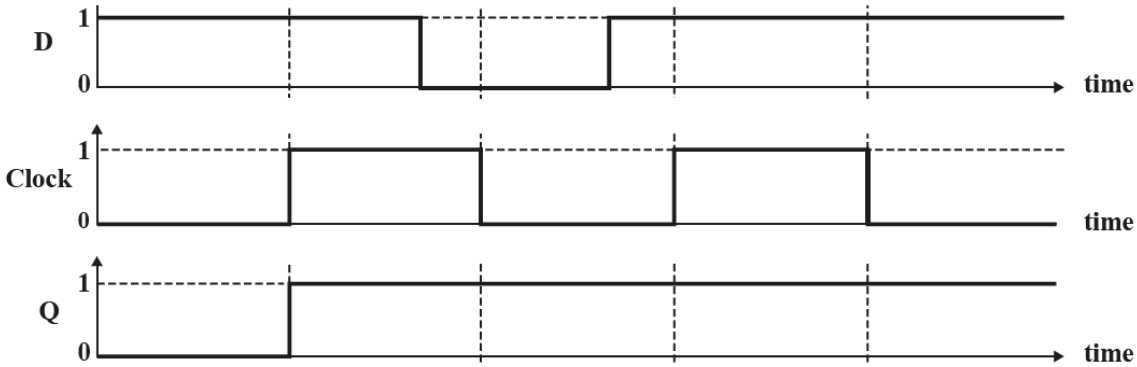

Fig. 12

[2]

The timing diagram for a rising edge triggered D-type flip-flop is shown in Fig. 12.

Draw a ring around each of the rising edges of the clock in Fig. 12.

Question 6 was perhaps the most successfully answered question on the exam paper, with candidates demonstrating good understanding of digital logic circuits, Boolean algebra, truth tables and timing diagrams.

Copyright information

Q3 Fig 7: © Romanchuck Dimitry, Shutterstock Photo Library, www.shutterstock.com

© OCR 2019

Supporting you

For further details of this qualification please visit the subject webpage.

Review of results

If any of your students' results are not as expected, you may wish to consider one of our review of results services. For full information about the options available visit the OCR website. If university places are at stake you may wish to consider priority service 2 reviews of marking which have an earlier deadline to ensure your reviews are processed in time for university applications.

Mark grade boundaries

Find the grade boundaries for this series on the OCR website.

CPD Training

Attend one of our popular CPD courses to hear exam feedback directly from a senior assessor or drop in to an online Q&A session.

Please find details for all our courses on the relevant subject page on our website.

www.ocr.org.uk

The small print

OCR Resources: *the small print*

OCR's resources are provided to support the delivery of OCR qualifications, but in no way constitute an endorsed teaching method that is required by OCR. Whilst every effort is made to ensure the accuracy of the content, OCR cannot be held responsible for any errors or omissions within these resources. We update our resources on a regular basis, so please check the OCR website to ensure you have the most up to date version.

This resource may be freely copied and distributed, as long as the OCR logo and this small print remain intact and OCR is acknowledged as the originator of this work.

Our documents are updated over time. Whilst every effort is made to check all documents, there may be contradictions between published support and the specification, therefore please use the information on the latest specification at all times. Where changes are made to specifications these will be indicated within the document, there will be a new version number indicated, and a summary of the changes. If you do notice a discrepancy between the specification and a resource please contact us at: resources.feedback@ocr.org.uk.

Whether you already offer OCR qualifications, are new to OCR, or are considering switching from your current provider/awarding organisation, you can request more information by completing the Expression of Interest form which can be found here: www.ocr.org.uk/expression-of-interest

Please get in touch if you want to discuss the accessibility of resources we offer to support delivery of our qualifications: resources.feedback@ocr.org.uk

Looking for a resource?

There is now a quick and easy search tool to help find **free** resources for your qualification:

www.ocr.org.uk/i-want-to/find-resources/

www.ocr.org.uk

OCR Customer Support Centre

Vocational qualifications

Telephone 02476 851509
Facsimile 02476 851633
Email vocational.qualifications@ocr.org.uk

OCR is part of Cambridge Assessment, a department of the University of Cambridge. *For staff training purposes and as part of our quality assurance programme your call may be recorded or monitored.*

© **OCR 2019** Oxford Cambridge and RSA Examinations is a Company Limited by Guarantee. Registered in England. Registered office The Triangle Building, Shaftesbury Road, Cambridge, CB2 8EA. Registered company number 3484466. OCR is an exempt charity.

Cambridge Assessment

CERTIFIED ISO 9001

UKAS MANAGEMENT SYSTEMS 001