CAMBRIDGE TECHNICALS

OCR
Oxford Cambridge and RSA

CAMBRIDGE TECHNICALS LEVEL 2 (2016)

Examiners' report

SPORT AND PHYSICAL ACTIVITY

05889, 05885, 05886

Unit 1 Summer 2022 series

Version 1

ocr.org.uk/cambridgetechnicals

Contents

Introduction 4
Unit 1 series overview 5
General comments on the paper 6
Learning outcome 1: questions 1 - 16 6
Learning outcome 2: questions 17 - 28 6
Learning outcome 3: questions 29 - 34 6
Learning outcome 4: questions 35 - 40 7
Appendix 1 Questions 8
Question 1 8
Question 2 9
Question 3 10
Question 4 11
Question 5 12
Question 6 12
Question 7 13
Question 8 13
Question 9 14
Question 10 14
Question 11 15
Question 12 15
Question 13 16
Question 14 17
Question 15 18
Question 16 19
Question 17 19
Question 18 20
Question 19 20
Question 20 21
Question 21 21
Question 22 22
Question 23 23
Question 24 24
Question 25 25
Question 26 26

© OCR 2022

Question 27 26
Question 28 27
Question 29 27
Question 30 28
Question 31 29
Question 32 30
Question 33 31
Question 34 32
Question 35 33
Question 36 33
Question 37 34
Question 38 35
Question 39 36
Question 40 37
Copyright information 37

© OCR 2022

Introduction

Our examiners' reports are produced to offer constructive feedback on candidates' performance in the examinations. They provide useful guidance for future candidates.

The reports will include a general commentary on candidates' performance, identify technical aspects examined in the questions and highlight good performance and where performance could be improved. The reports will also explain aspects which caused difficulty and why the difficulties arose, whether through a lack of knowledge, poor examination technique, or any other identifiable and explainable reason.

Where overall performance on a question/question part was considered good, with no particular areas to highlight, these questions have not been included in the report.

A full copy of the question paper is attached as an Appendix and the mark scheme can be downloaded from OCR.

Would you prefer a Word version?

Did you know that you can save this PDF as a Word file using Acrobat Professional?

Simply click on **File > Export to** and select **Microsoft Word**

(If you have opened this PDF in your browser you will need to save it first. Simply right click anywhere on the page and select **Save as . . .** to save the PDF. Then open the PDF in Acrobat Professional.)

If you do not have access to Acrobat Professional, there are a number of **free** applications available that will also convert PDF to Word (search for PDF to Word converter).

© OCR 2022

Unit 1 series overview

This was the eighth series of assessment for this unit. The unit contains a large breadth of knowledge and, as is to be expected, candidates performed better on some Learning Objectives (LOs) than others with performance on LO1 giving the highest overall outcome, while performance on LO2 was least successful.

Candidates who did well on this paper generally did the following:	Candidates who did less well on this paper generally did the following:
• performed well across each of the four learning objectives.	• had gaps in their knowledge in relation to individual Learning Objectives or across the unit specification content.

© OCR 2022

General comments on the paper

The majority of the candidates achieved marks between 19 and 28 out of the 40 marks available. The lowest mark point was 8 and the highest mark point was 36.

Learning outcome 1: questions 1 - 16

This LO covers core anatomy and the physiology of the musculo-skeleton. The candidates performed well on Questions 5, 6, 14 and 15 – particularly Question 15 (which required the identification of muscles in the back). The questions candidates found most difficult within this section were Question 10 (muscular benefits of playing sport) and Question 4 (naming the type of joint within the pelvic girdle), with only a minority of candidates getting these questions correct.

Assessment for learning

Students should be encouraged to practice the skill of naming specific parts of a diagram, as this style of question often features in the exam.

Learning outcome 2: questions 17 - 28

This LO covers the cardio-vascular and respiratory systems. This LO contains content of a technical nature and terminology where component names and functions can be easily confused, and performance within this section suggests that candidates continue to struggle, as this was the lowest scoring LO on the exam.

Questions 25, 26 and 27 were the best answered in this LO, but still most candidates failed to answer them correctly. Question 19 had the lowest outcomes on the exam (about a blood vessel). Candidates also found the rest of the Questions in this LO quite demanding.

Assessment for learning

This LO has historically seen some of the lowest correct response rates. It is important that candidates are familiar with this part of the specification.

Learning outcome 3: questions 29 - 34

This LO relates to health measurements such as BMI, blood pressure and body fat and the candidates need to know normative data and standard values and classifications for some of these elements of the section in order to answer the questions.

This was the second least successfully answered section within the examination. Performance was least successful on Question 29 (related to the definition of lung capacity). Questions 30 and 31 (interpretation of body fat data) performed best within this section of the exam with the majority of candidates selecting the correct response on each of these two questions

© OCR 2022

Learning outcome 4: questions 35 - 40

LO4 is about the trends in participation within sport and physical activity. The candidates do not need to know or to be able to recall statistics themselves (in contrast to LO3) as this data can vary significantly over time and as between sources. With this in mind, the relevant information is provided within the test and the candidates have to be able to correctly respond to the stimulus data which is provided.

Question 40 was the least well performing question within this section and it related to the activity levels of children with or without a disability. By contrast, the majority of candidates successfully answered Question 37 (simply relating to the interpretation graphical data). Overall, the candidates performed quite successfully on this section of the question paper.

© OCR 2022

Appendix 1 Questions

Question 1

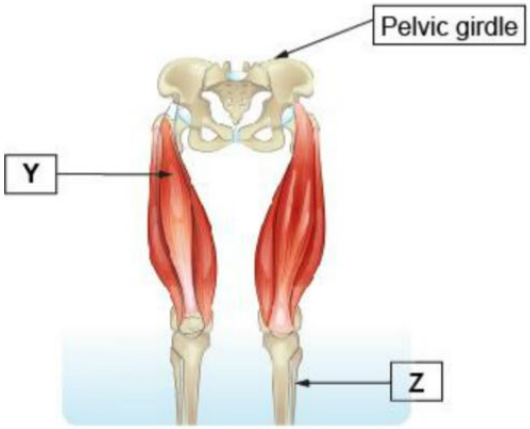

Fig. 1

On **Fig. 1**, name the muscle labelled **Y**.

A Abdominals

B Femur

C Hamstrings

D Quadriceps

[1]

© OCR 2022

Question 2

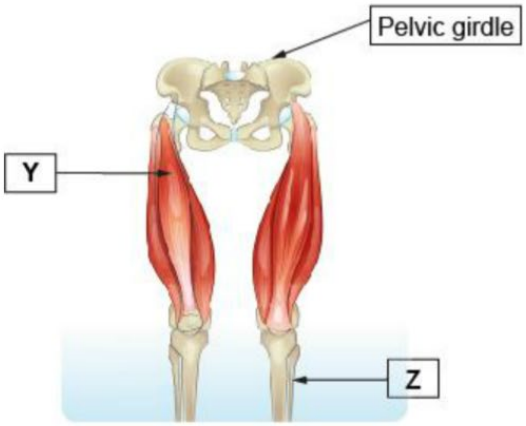

Fig. 1

On **Fig. 1**, name the bone that fits into the pelvic girdle.

A Femur

B Fibula

C Humerus

D Tibia

[1]

© OCR 2022

Question 3

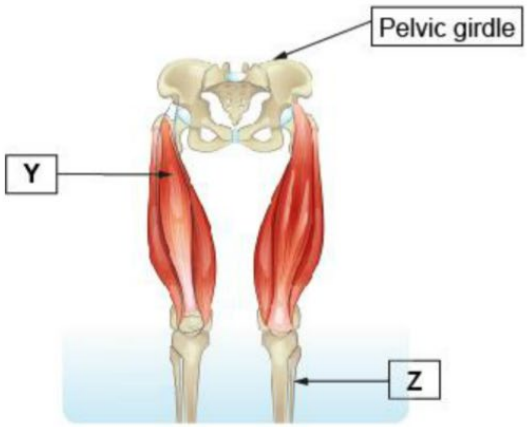

Fig. 1

On **Fig. 1**, name the bone labelled **Z**.

A Femur

B Fibula

C Patella

D Tibia

[1]

© OCR 2022

Question 4

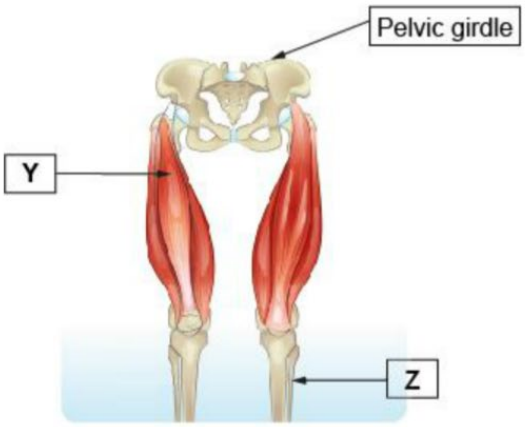

Fig. 1

On **Fig. 1**, name the type of joint at the pelvic girdle.

A Ball and socket

B Hinge

C Hip

D Rotation

[1]

© OCR 2022

Question 5

Which of the following bones is **not** located at the elbow joint?

A Humerus

B Patella

C Radius

D Ulna

[1]

Question 6

What is the main purpose of the cranium?

A Blood production

B Movement

C Protection

D Support

[1]

© OCR 2022

Question 7

What connective tissue attaches muscle to bone?

A Cartilage

B Ligaments

C Synovial fluid

D Tendons

[1]

Question 8

What is the main purpose of synovial fluid?

A Joins bone together

B Maintain joint stability

C Prevent friction

D Storage of minerals

[1]

© OCR 2022

Question 9

Which one of the following is a positive physiological effect of sport and physical activity on the skeleton?

A Decreased bone density

B Increased bone density

C Increased hypertrophy

D Increased risk of osteoporosis

[1]

Question 10

Which one of the following is a muscular health benefit from playing regular sport?

A Decreased mobility

B Improved flexibility

C Improved metabolic rate

D Less chance of osteoarthritis

[1]

© OCR 2022

Question 11

Name the type of joint found in the thumb.

A Condyloid

B Gliding

C Hinge

D Saddle

[1]

Question 12

Which one of the following movement types best describes a twisting movement that takes place at the hips during a golf swing?

A Adduction

B Extension

C Flexion

D Rotation

[1]

© OCR 2022

Question 13

Which one of the following is a function of the skeleton?

A Production of calcium

B Production of glycogen

C Storage of lactic acid

D Storage of minerals

[1]

© OCR 2022

Question 14

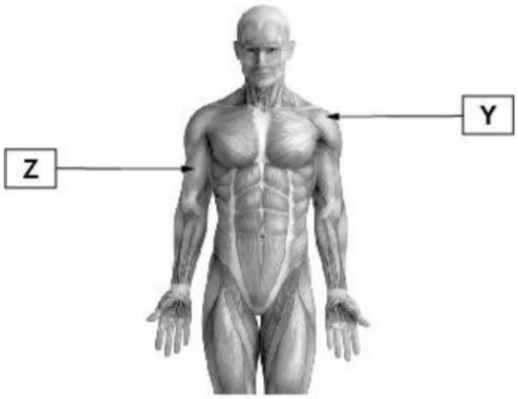

Fig. 2

On **Fig. 2**, label **Y** shows the:

A Abdominals

B Bicep

C Deltoid

D Tricep

[1]

© OCR 2022

Question 15

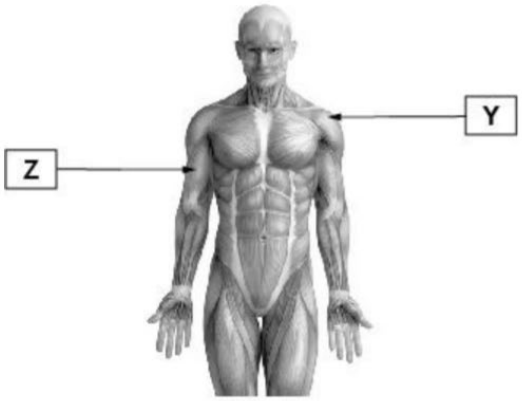

Fig. 2

On **Fig. 2**, label **Z** shows the:

A Abdominals

B Bicep

C Pectorals

D Tricep

[1]

© OCR 2022

Question 16

Which one of the following is **not** a long-term health benefit of sport and physical activity?

A Increase in coordination

B Increase in fatigue

C Increase in flexibility

D Increase in speed

[1]

Question 17

What part of the heart receives deoxygenated blood from the vena cava?

A Arteries

B Atria

C Veins

D Ventricles

[1]

© OCR 2022

Question 18

What part of the heart pumps deoxygenated blood to the lungs and oxygenated blood to the rest of the body?

A Aorta

B Arteries

C Atria

D Ventricles

[1]

Question 19

Which blood vessel has the largest lumen?

A Aorta

B Arteries

C Capillaries

D Veins

[1]

© OCR 2022

Question 20

What is the correct passage of blood flow through the heart from the vena cava to the lungs?

A Atria to ventricles to pulmonary artery

B Atria to ventricles to pulmonary vein

C Ventricles to atria to pulmonary artery

D Ventricles to atria to pulmonary vein

[1]

Question 21

Which blood vessels carry blood under the lowest pressure?

A Arteries

B Capillaries

C Red blood cells

D Veins

[1]

© OCR 2022

Question 22

Which of the following are all components of blood?

A Red cells, platelets and lactic acid

B White and red cells and glycogen

C White and yellow cells and plasma

D White cells, plasma and platelets

[1]

© OCR 2022

Question 23

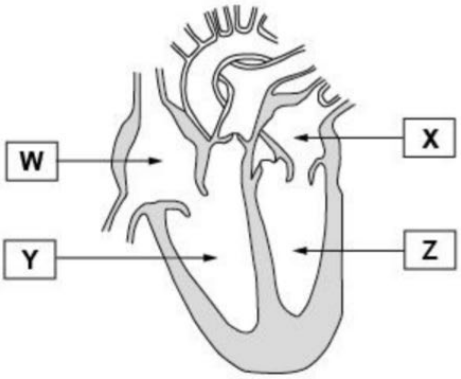

Fig. 3

Fig. 3 shows a picture of the heart.

On **Fig. 3**, name the part of the heart labelled **Y** and **Z**.

A Arteries

B Atria

C Valves

D Ventricles

[1]

© OCR 2022

Question 24

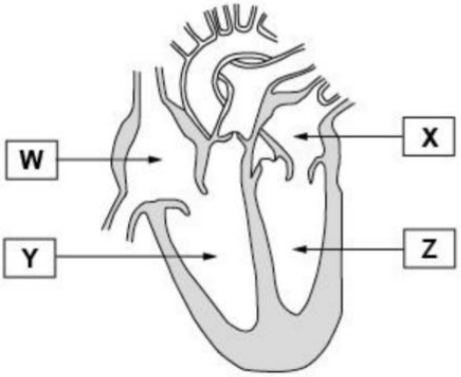

Fig. 3

Fig. 3 shows a picture of the heart.

On **Fig. 3**, what parts of the heart contain deoxygenated blood?

A **W** and **X**

B **W** and **Y**

C **X** and **Z**

D **Y** and **Z**

[1]

© OCR 2022

Question 25

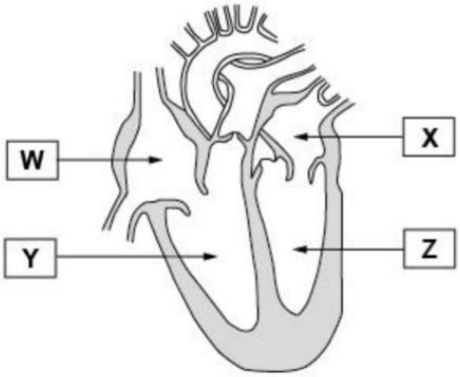

Fig. 3

Fig. 3 shows a picture of the heart.

On **Fig. 3**, what controls the blood flow between **X** and **Z**?

A Cartilage

B Intercostals

C Septum

D Valves

[1]

© OCR 2022

Question 26

What happens to the number of capillaries after playing sport for a few months?

A Decreases

B Increases

C Increases and decreases

D Remains the same

[1]

Question 27

Which one of the following is located within the lungs?

A Bronchi

B Epiglottis

C Pharynx

D Trachea

[1]

© OCR 2022

Question 28

What is the diaphragm made of?

A Air sacs of alveoli

B Layer of cartilage

C Sheet of muscle

D Synovial fluid

[1]

Question 29

What is lung capacity?

A The amount of air that can be breathed out

B The amount of air your lungs can hold

C The amount of breaths taken in one minute

D The amount of oxygen your lungs can hold

[1]

© OCR 2022

Question 30

How is BMI measured?

A Using a calculation involving weight and height

B Using a peak flow test

C Using a sphygmomanometer

D Using a stethoscope

[1]

© OCR 2022

Question 31

Using **Table 1** BMI, who is classed as underweight?

Name	Gender	BMI	Body fat percentage
Kofi	Male	18	15
Sundip	Female	24	30
Jack	Male	41	29
Jane	Female	19	28

Table 1

A Jack

B Jane

C Kofi

D Sundip

[1]

© OCR 2022

Question 32

Using **Table 1** BMI, which two people are **not** a healthy weight?

Name	Gender	BMI	Body fat percentage
Kofi	Male	18	15
Sundip	Female	24	30
Jack	Male	41	29
Jane	Female	19	28

Table 1

A Jack and Kofi

B Kofi and Jane

C Kofi and Sundip

D Sundip and Jane

[1]

© OCR 2022

Question 33

Using **Table 1**, who is classed as an obese body fat percentage?

Name	Gender	BMI	Body fat percentage
Kofi	Male	18	15
Sundip	Female	24	30
Jack	Male	41	29
Jane	Female	19	28

Table 1

A Jack

B Jane

C Kofi

D Sundip

[1]

© OCR 2022

Question 34

Using **Table 1**, which two people have an acceptable body fat percentage?

Name	Gender	BMI	Body fat percentage
Kofi	Male	18	15
Sundip	Female	24	30
Jack	Male	41	29
Jane	Female	19	28

Table 1

A Jack and Sundip

B Kofi and Jane

C Kofi and Sundip

D Sundip and Jane

[1]

© OCR 2022

Question 35

Which one of the following is a barrier to regular participation in sport and physical activity?

A Being a single parent

B Good health and well being

C High income

D Provision of activities at work

[1]

Question 36

Which one of the following is **not** an example of specialised activity programming?

A Half price gym fees for new members

B Mother and toddler get active sessions

C Over 50s ladies aqua aerobics

D Wheelchair rugby coaching

[1]

© OCR 2022

Question 37

Using **Fig. 4**, what percentage of children do less than an average of 30 minutes physical activity a day?

Item removed due to third party copyright restrictions

A 24.2

B 29.0

C 46.8

D 71

[1]

© OCR 2022

Question 38

Using **Fig. 4**, how many children and young people are meeting the guidelines for taking part in physical activity?

Item removed due to third party copyright restrictions

A 1.7 million

B 2.1 million

C 3.3 million

D None

[1]

© OCR 2022

Question 39

Using **Fig. 5**, what percentage of children and young people with a disability or long-term health condition in Years 7-11 are likely to be less active?

Item removed due to third party copyright restrictions

A 17%

B 22%

C 31%

D 34%

[1]

© OCR 2022

Question 40

Using **Fig. 5**, in which year groups were children with no disability or long-term health condition **less active** than children with a disability or long-term health condition?

Item removed due to third party copyright restrictions

A Years 1–2

B Years 3–6

C Years 7–11

D None of the year groups

[1]

Copyright information

Any reference to existing companies or organisations is entirely coincidental and is not intended as a depiction of those companies or organisations.

© OCR 2022

Supporting you

Post-results services

If any of your students' results are not as expected, you may wish to consider one of our post-results services. For full information about the options available visit the OCR website.

Keep up-to-date

We send a weekly roundup to tell you about important updates. You can also sign up for your subject specific updates.
If you haven't already, sign up here.

OCR Professional Development

Attend one of our popular CPD courses to hear directly from a senior assessor or drop in to a Q&A session. Most of our courses are delivered live via an online platform, so you can attend from any location.

Please find details for all our courses on the relevant subject page on our website or visit OCR professional development.

Signed up for ExamBuilder?

ExamBuilder is the question builder platform for a range of our GCSE, A Level, Cambridge Nationals and Cambridge Technicals qualifications. Find out more.

ExamBuilder is **free for all OCR centres** with an Interchange account and gives you unlimited users per centre. We need an Interchange username to validate the identity of your centre's first user account for ExamBuilder.

If you do not have an Interchange account please contact your centre administrator (usually the Exams Officer) to request a username, or nominate an existing Interchange user in your department.

Need to get in touch?

If you ever have any questions about OCR qualifications or services (including administration, logistics and teaching) please feel free to get in touch with our customer support centre.

Call us on
01223 553998

Alternatively, you can email us on
support@ocr.org.uk

For more information visit
- **ocr.org.uk/qualifications/resource-finder**
- **ocr.org.uk**
- **/ocrexams**
- **/ocrexams**
- **/company/ocr**
- **/ocrexams**

We really value your feedback

Click to send us an autogenerated email about this resource. Add comments if you want to. Let us know how we can improve this resource or what else you need. Your email address will not be used or shared for any marketing purposes.

I like this **I dislike this**

Please note – web links are correct at date of publication but other websites may change over time. If you have any problems with a link you may want to navigate to that organisation's website for a direct search.

CAMBRIDGE
UNIVERSITY PRESS & ASSESSMENT

OCR is part of Cambridge University Press & Assessment, a department of the University of Cambridge.

For staff training purposes and as part of our quality assurance programme your call may be recorded or monitored. © OCR 2022 Oxford Cambridge and RSA Examinations is a Company Limited by Guarantee. Registered in England. Registered office The Triangle Building, Shaftesbury Road, Cambridge, CB2 8EA. Registered company number 3484466. OCR is an exempt charity.

OCR operates academic and vocational qualifications regulated by Ofqual, Qualifications Wales and CCEA as listed in their qualifications registers including A Levels, GCSEs, Cambridge Technicals and Cambridge Nationals.

OCR provides resources to help you deliver our qualifications. These resources do not represent any particular teaching method we expect you to use. We update our resources regularly and aim to make sure content is accurate but please check the OCR website so that you have the most up to date version. OCR cannot be held responsible for any errors or omissions in these resources.

Though we make every effort to check our resources, there may be contradictions between published support and the specification, so it is important that you always use information in the latest specification. We indicate any specification changes within the document itself, change the version number and provide a summary of the changes. If you do notice a discrepancy between the specification and a resource, please contact us.

You can copy and distribute this resource freely if you keep the OCR logo and this small print intact and you acknowledge OCR as the originator of the resource.

OCR acknowledges the use of the following content: N/A

Whether you already offer OCR qualifications, are new to OCR or are thinking about switching, you can request more information using our Expression of Interest form.

Please get in touch if you want to discuss the accessibility of resources we offer to support you in delivering our qualifications.