OCR
Oxford Cambridge and RSA

Accredited

GCSE (9–1) Geography B (Geography for Enquiring Minds)

J384/01 Our Natural World

Sample Resource Booklet Version 1.6

Time allowed: 1 hour 30 minutes

INSTRUCTIONS

- Do not send this Resource Booklet for marking. Keep it in the centre or recycle it.

INFORMATION

- This document has **12** pages.

© OCR 2025

BLANK PAGE

Figure 1

A Geographical Information System (GIS) map showing earthquake hazard distribution

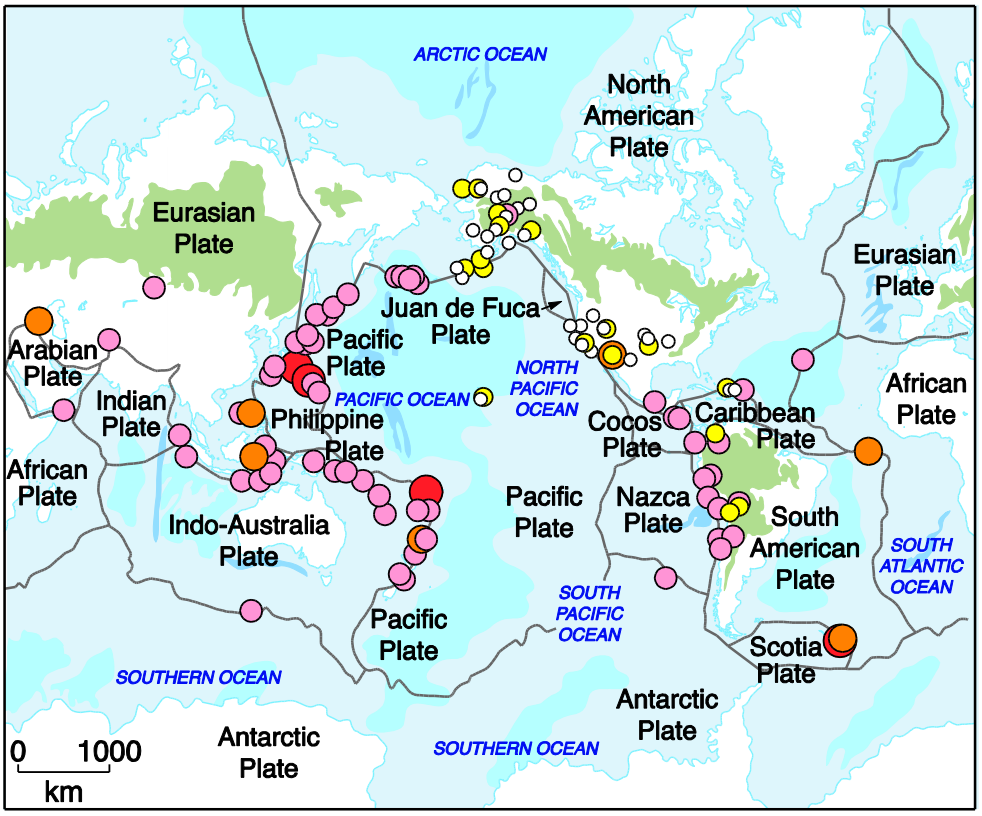

Key

Earthquake magnitude

- 2.50 – 3.37
- 3.38 – 4.25
- 4.26 – 5.13
- 5.14 – 6.01
- 6.02 – 6.90

Earth's Tectonic Plates

Figure 2

An OS map extract showing part of the South coast of England

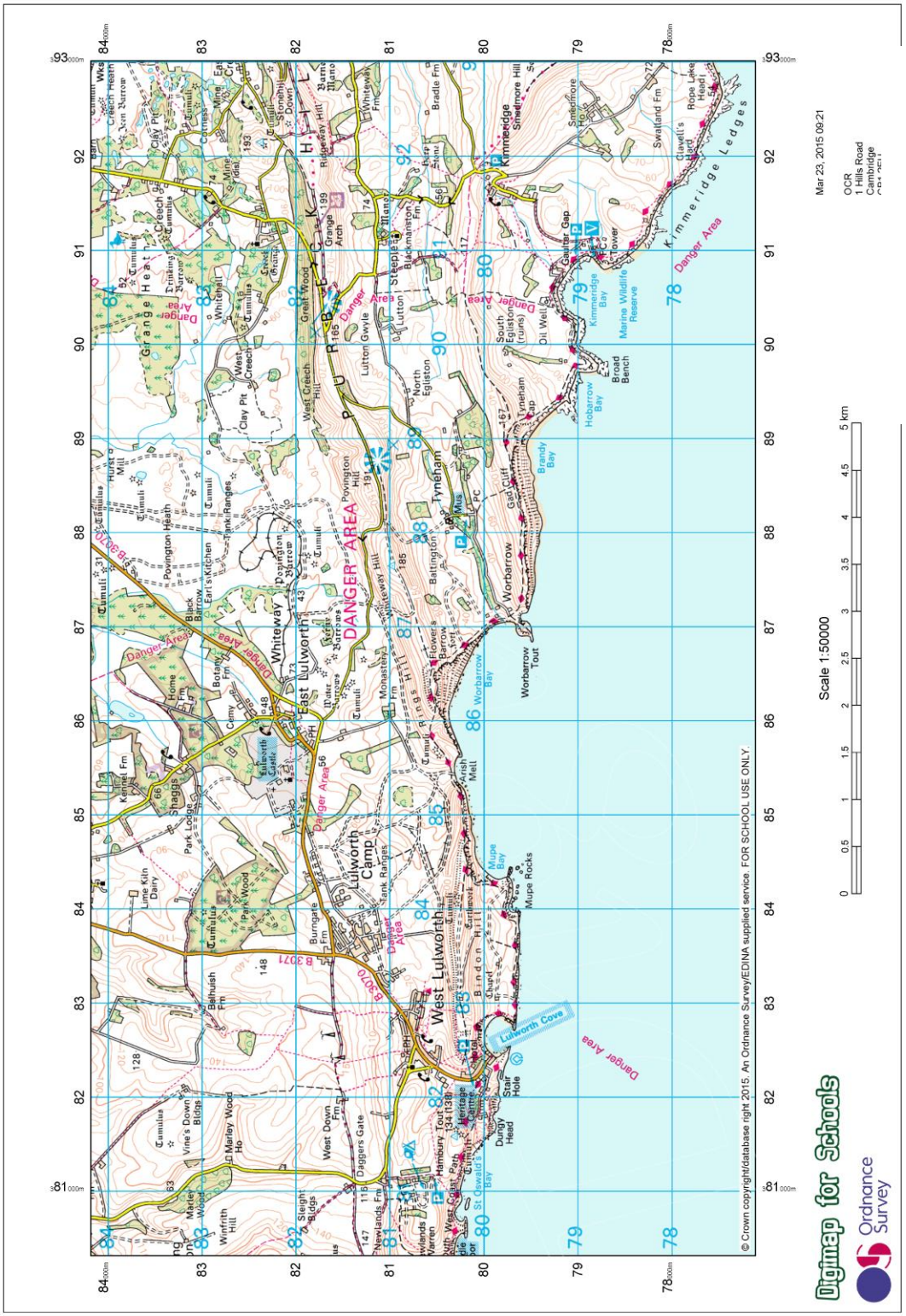

Ordnance Survey

OS Landranger / 1:50 000 Scale Colour Raster

Communications

ROADS AND PATHS | VOIES DE COMMUNICATION | STRASSEN UND WEGE

Service area
M1
Elevated
Junction number 1
En Viaduc
Erhöht

Not necessarily rights of way

Motorway (dual carriageway)
Autoroute (chaussées séparées) avec aire de service et échangeur numéroté
Autobahn (zweibahnig) mit Servicestation und Anschlussstelle sowie Nummer der Anschlussstelle

Unfenced
A 470
Dual carriageway
Chaussées séparées
Zweibahnige Strasse

Primary Route
Itinéraire principal
Fernstrasse

Primary routes form a network of recommended through routes which complement the motorway system

Sans clôture
A 493
Footbridge
Passerelle
Fussgängerbrücke

Main road
Route principale
Hauptstrasse

Road under construction
Route en construction
Strasse im Bau

Nicht eingezäunt
B 4518

Secondary road
Route secondaire
Nebenstrasse

A 855
B 885

Narrow road with passing places
Route étroite avec voies de dépassement
Enge Strasse mit Ausweichstellen

Bridge
Pont
Brücke

Road generally more than 4m wide
Route généralement de plus de 4m de largeur
Strasse, im allg.über 4m breit

Road generally less than 4m wide
Route généralement de moins de 4m de largeur
Strasse, im allg.unter 4m breit

Other road, drive or track
Autre route, allée ou sentier
Sonstige Strasse, Zufahrt oder Feldweg

Path Sentier Fussweg

Gradient: steeper than 20% (1 in 5), 14% to 20% (1 in 7 to 1 in 5)
Pente: Supérieure à 20% (1 pour 5), 14% à 20% (1 pour 7 à 1 pour 5)
Steigung über 20%, 14% bis 20%

Gates
Barrières
Schranken

Road tunnel
Tunnel routier
Strassentunnel

Ferry P
Ferry (passenger)
Bac pour piétons
Personenfähre

Ferry V
Ferry (vehicle)
Bac pour véhicules
Autofähre

General Information

LAND FEATURES

- Cutting, embankment
- Electricity transmission line (pylons shown at standard spacing)
- Pipe line (arrow indicates direction of flow)
- ruin — Buildings
- Important building (selected)
- Bus or coach station
- Glass Structure
- Heliport
- Current or former place of worship; with tower with spire, minaret or dome
- Place of worship
- Triangulation pillar
- Mast
- Wind pump, wind turbine
- Windmill with or without sails
- Graticule intersection at 5' intervals
- Landfill site or slag/spoil heap
- Coniferous wood
- Non-coniferous wood
- Mixed wood
- Orchard
- Park or ornamental ground
- Forestry Commission land
- National Trust-always open
- National Trust-limited access, observe local signs
- National Trust for Scotland - always open
- National Trust for Scotland - limited access, observe local signs

WATER FEATURES Contour values in lakes are in metres

Marsh or salting
Towpath
Lock
Slopes
Cliff
High water mark
Low water mark
Flat rock
Lighthouse (in use)
Aqueduct
Canal
Ford
Weir
Normal tidal limit
Sand Dunes
Beacon
Lake
Footbridge
Bridge
Lighthouse (disused)
Shingle
Mud
Canal (dry)

HEIGHTS

50 Contours are at 10 metres vertical interval

·144 Heights are to the nearest metre above mean sea level

Surface heights are to the nearest metre above mean sea level. Where two heights are shown, the first is the height of the natural ground in the location of the triangulation pillar, and the second (in brackets) to a separate point which is the highest natural summit.

Tourist Information

TOURIST INFORMATION | RENSEIGNEMENTS TOURISTIQUES | TOURISTENINFORMATION

- Viewpoint / Point de vue / Aussichtspunkt
- Visitor centre / Centre pour visiteurs / Besucherzentrum
- Walks / Trails / Promenades / Wanderwege
- Nature reserve / Réserve naturelle / Naturschutzgebiet
- Parking / Parking / Parkplatz
- Youth hostel / Auberge de jeunesse / Jugendherberge
- Golf course or links / Terrain de golf / Golfplatz
- Garden / Jardin / Garten
- Camp site/caravan site / Terrain de camping/Terrain pour caravanes / Campingplatz/Wohnwagenplatz
- Selected places of tourist interest / Endroits d'un intérêt touristique particulier / Ausgewählter Platz von touristischem Interesse
- Information centre, all year / seasonal / Office de tourisme, ouvert toute l'année / en saison / Informationsbüro, ganzjährig / saisonal
- Picnic site / Emplacement de pique-nique / Picknickplatz
- P&R Park & Ride, all year / seasonal / Parking et navette, ouvert toute l'année / en saison / Park & Ride, ganzjährig / saisonal
- Telephone, public / roadside assistance / Téléphone, public/ borne d'appel d'urgence / Telefon, öffentlich / Notrufsäule
- Recreation / leisure / sports centre / Centre de détente / loisirs / sports / Erholungs- / Freizeit- / Sportzentrum
- World Heritage site/area / Site du Patrimoine Mondial / Welterbestätte

ABBREVIATIONS See our website for full list

CH	Clubhouse	CG	Cattle grid
PH	Public house	P	Post office
PC	Public convenience (in rural area)	MP	Milepost
TH	Town hall, Guildhall or equivalent	MS	Milestone

ARCHAEOLOGICAL AND HISTORICAL INFORMATION

- Site of antiquity
- Visible earthwork
- VILLA Roman
- Castle Non-Roman
- Battlefield (with date)

Information provided by English Heritage for England and the Royal Commissions on the Ancient and Historical Monuments for Scotland and Wales

ROCK FEATURES

Outcrop
Cliff
Scree

Figure 3

A hot desert climate graph

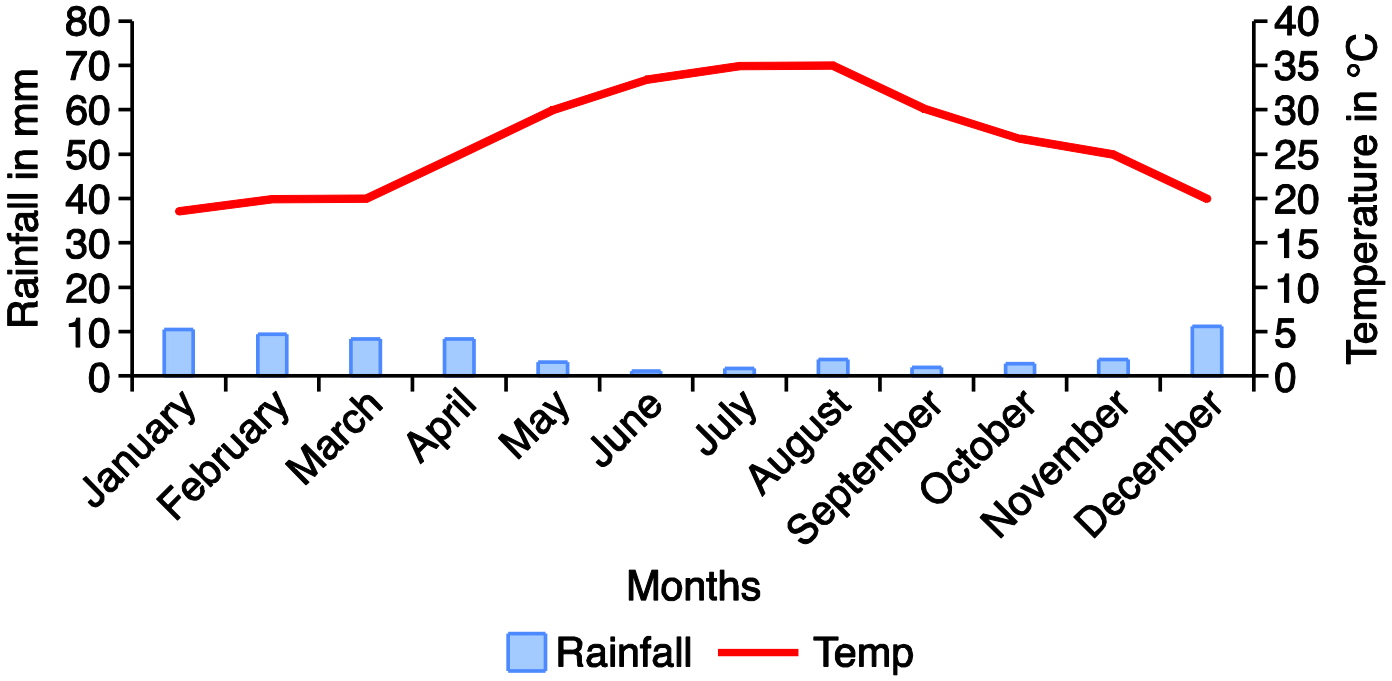

Figure 4

A photograph a student has taken on a fieldtrip

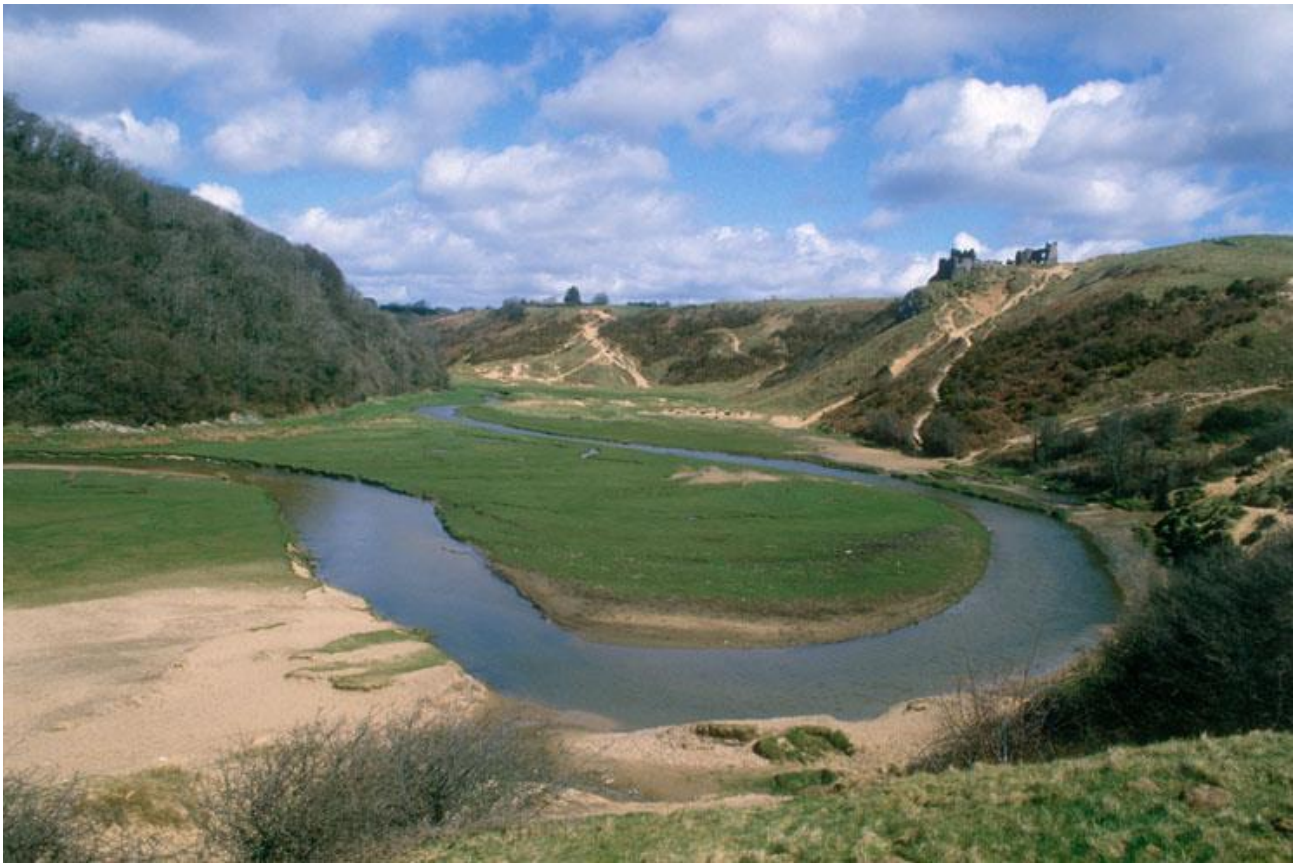

Figure 5

Photograph of groyne at Sheringham

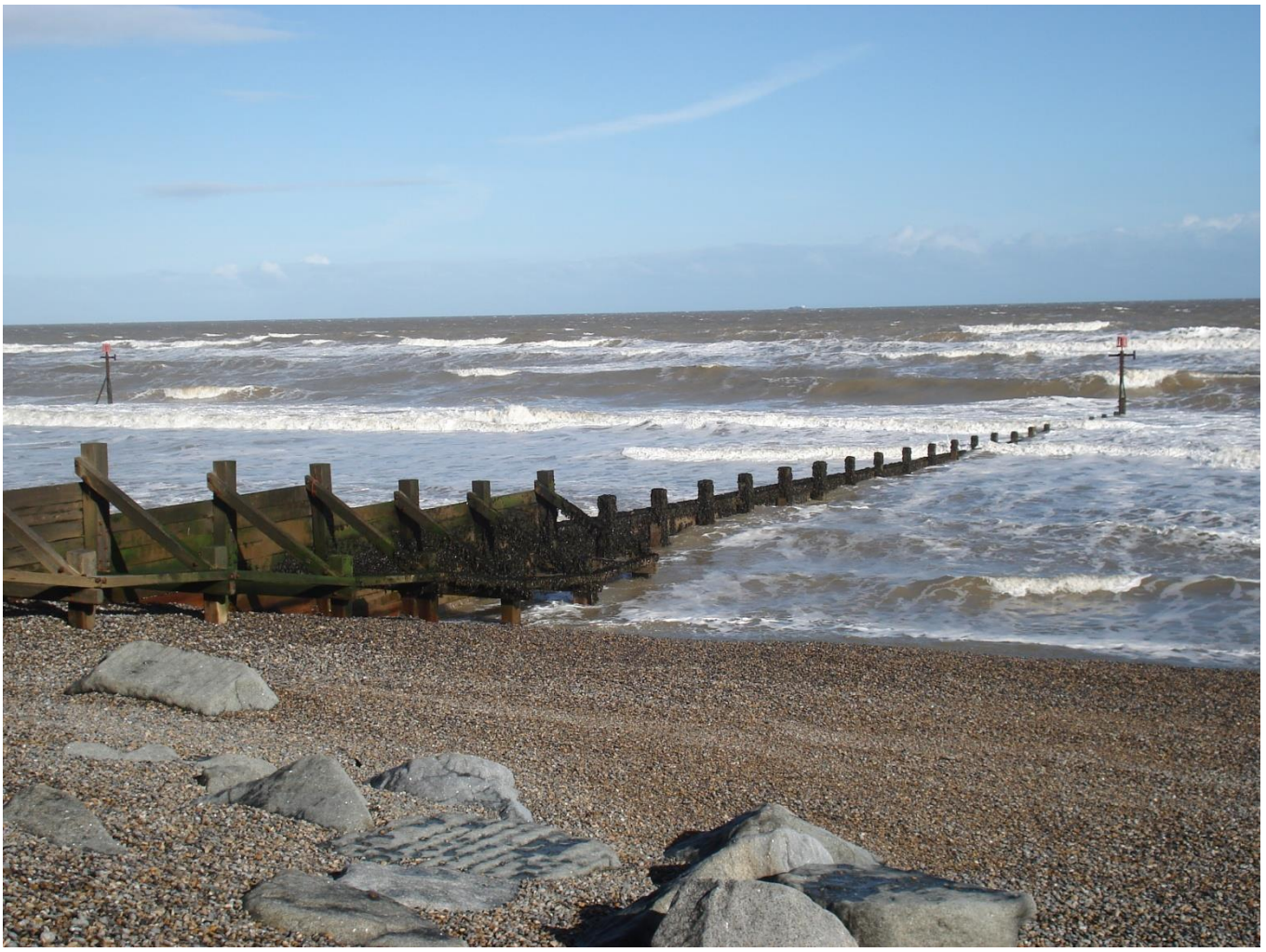

Figure 6

A diagram showing how to measure the depth from the top of the groyne to the beach sediment

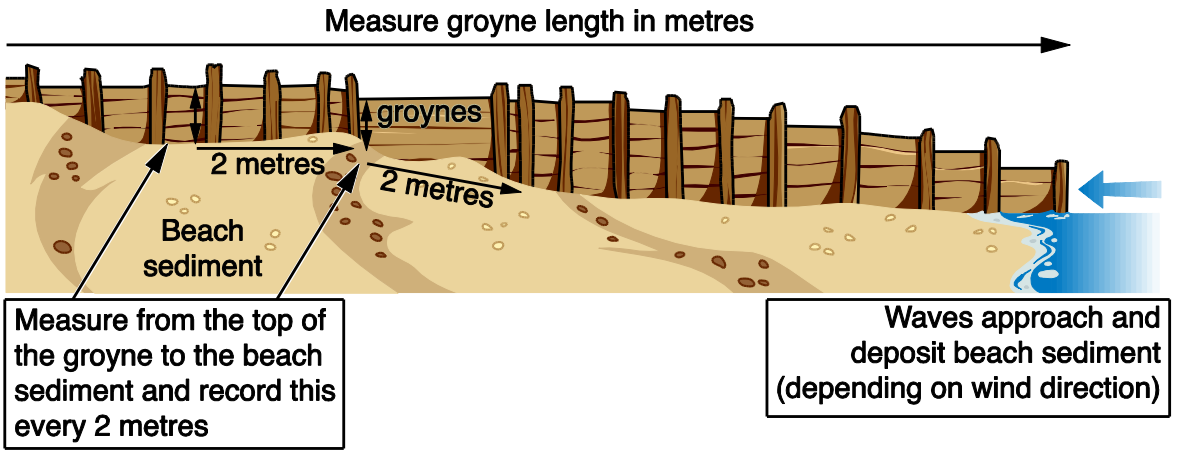

Figure 7

A graph of the depth from the top of the groyne to the beach sediment

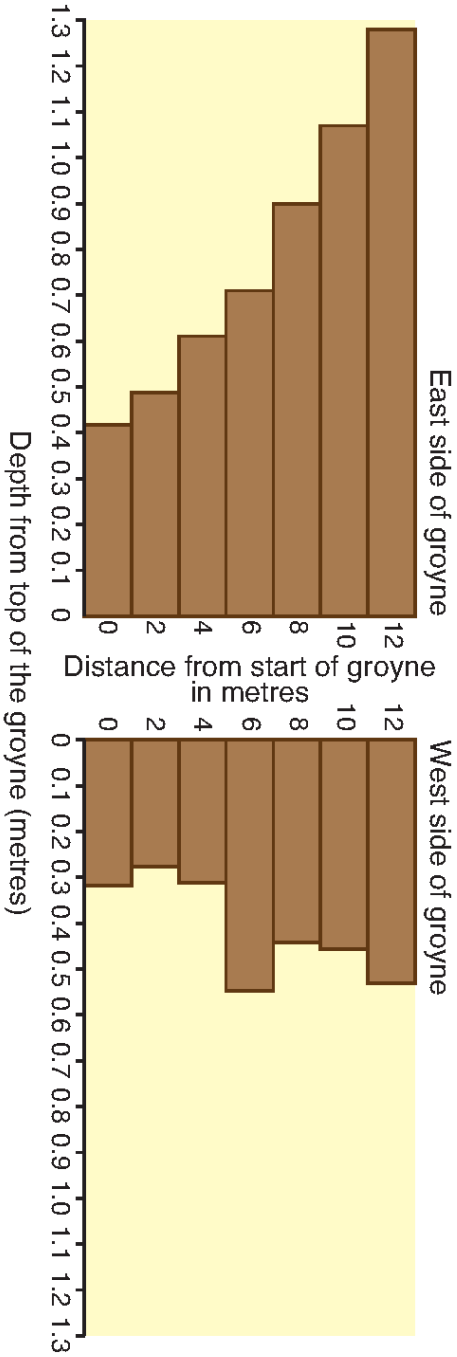

BLANK PAGE

Summary of updates

Date	Version	Details
July 2021	1.1	Updated copyright acknowledgements.
January 2024	1.5	Updated as part of accessibility improvements.
June 2025	1.6	Updated duration of question paper

Copyright Information:

Figure 2: OS map extract showing part of the South coast of England © Crown copyright (2015) Ordnance Survey (100043707)
Figure 4: © ARGO Images / Alamy Stock Photo. www.alamy.com Reproduced with permission.

OCR is committed to seeking permission to reproduce all third-party content that it uses in the assessment materials. OCR has attempted to identify and contact all copyright holders whose work is used in this paper. To avoid the issue of disclosure of answer-related information to candidates, all copyright acknowledgements are reproduced in the OCR Copyright Acknowledgements booklet. This is produced for each series of examinations and is freely available to download from our public website (www.ocr.org.uk) after the live examination series.

If OCR has unwittingly failed to correctly acknowledge or clear any third-party content in this assessment material, OCR will be happy to correct its mistake at the earliest possible opportunity.

For queries or further information please contact OCR, The Triangle Building, Shaftesbury Road, Cambridge, CB2 8EA.

OCR is part of the Cambridge Assessment Group; Cambridge Assessment is the brand name of University of Cambridge Local Examinations Syndicate (UCLES), which is itself a department of the University of Cambridge.